Specimen Maths Paper for 7+ entry

1. 7 toys add 6 more ☐

2. 9 sweets take 4 away ☐

3. 6 add ☐ = 10

4. 3 add ☐ = 20

5. What numbers are next. 3, 5, 7, ☐, ☐

6. What would I need to measure out some flour? Circle the correct one.

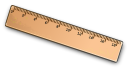

ruler

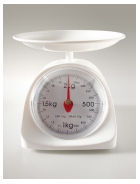

weighing scales

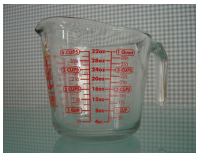

jug

7. What unit of measurement would I use? Circle the correct one.

cm **g** **ml**

8. What is 6 tens and 5 units

in numbers ☐

in words ☐

9. ☐ + 3 = 53

10. 60 + ☐ = 67

11. Circle the **EVEN** numbers.

14 **21** **32** **60**

12. 16 count on 20 is ☐

13. 83 count back 50 is ☐

14. Write the missing numbers.

2 double ☐ double ☐ double ☐

15. Draw the 3 correct coins needed to buy the 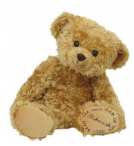 for 27p.

16. Mrs Jones had 12 sweets. She gave half to Aneesa.

Mrs Jones had ☐ sweets left.

17.

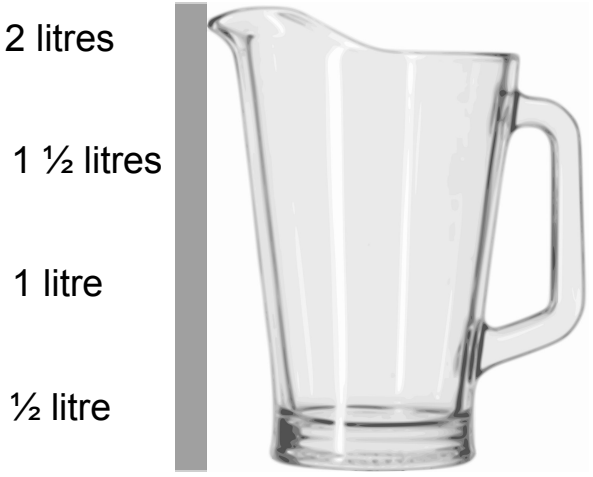

Priti filled the jug with 1 ½ litres of water. Colour in the water in the jug.

18. How much more water does Priti need to add to have 2 litres?

19. Complete this multiplication table.

x	2	3	5	10
2				
4				
6				

20.

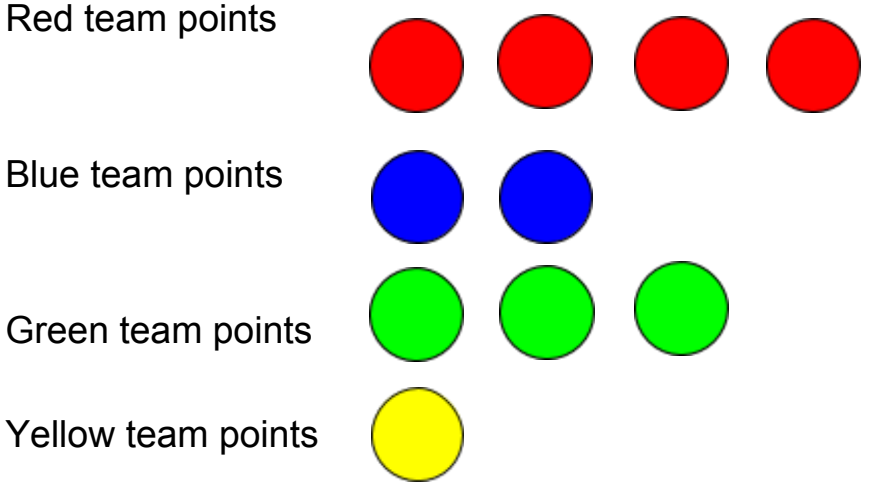

Look at this pictogram.

The Green team have scored ☐ points.

The Red team have scored ☐ more points than the Yellow team.

All 4 teams have scored a total of ☐ points.