11+ CENTRE
A stepping stone to success

NON-VERBAL REASONING

ODD ONE OUT

Paper 3
Challenging Level

Read the following instructions carefully:

1. The test has 20 questions in total and you have 10 minutes to complete it.
2. This is a multiple-choice test.
3. Work as carefully and as quickly as you can.
4. Answers should be marked on the answer sheet provided and not on this paper.
5. If you make a mistake, rub it out completely and put in your new answer.

Good Luck!

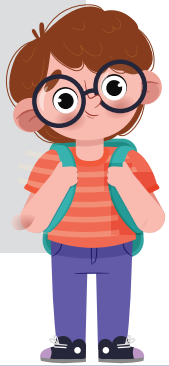

ODD ONE OUT

Instructions:

In each of the rows below there are five figures. Find one figure in each row that is the Odd One Out.

Example:

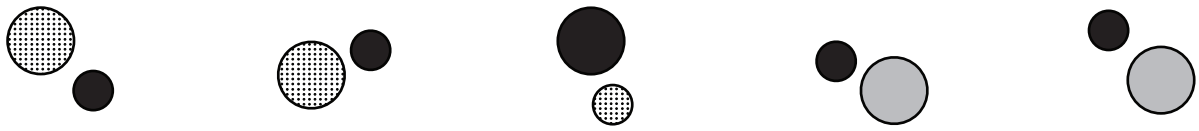

A B C D E

Answer:

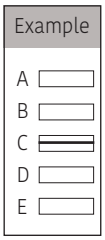

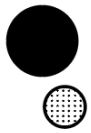

C

Explanation:

Each option has a smaller and a bigger circle. In A, B, D and E, the smaller circle is always blacks. In C, it's the bigger circle that is black. Therefore, C is the Odd One Out.

© 11pluscentre.co.uk
All Rights Reserved

Proceed to the next page
> > >

ODD ONE OUT

1

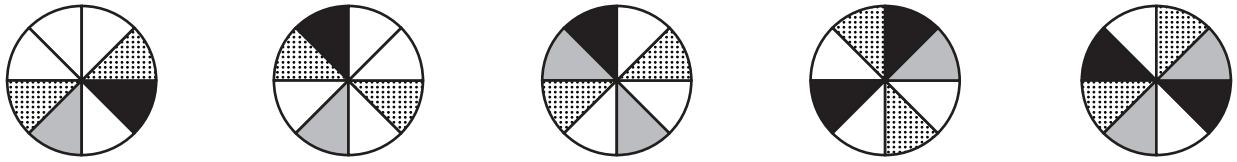

A B C D E

2

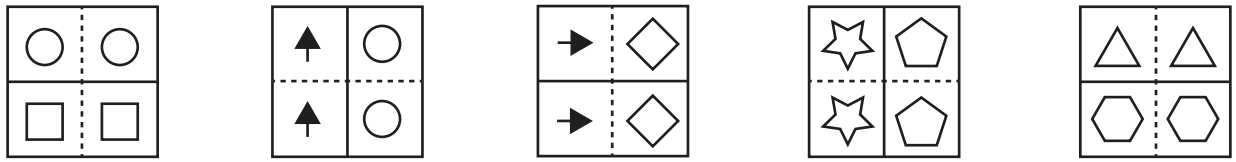

A B C D E

3

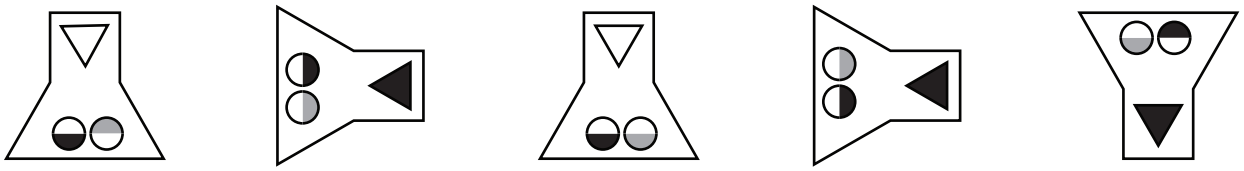

A B C D E

4

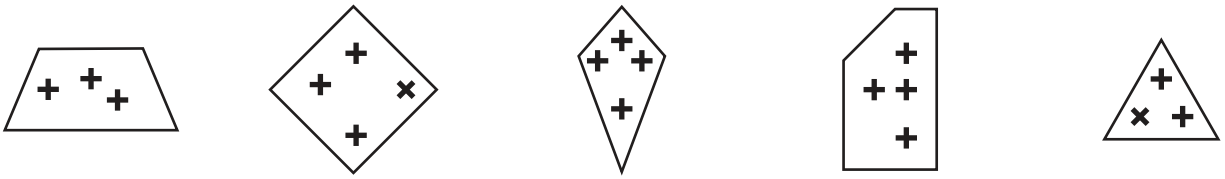

A B C D E

5

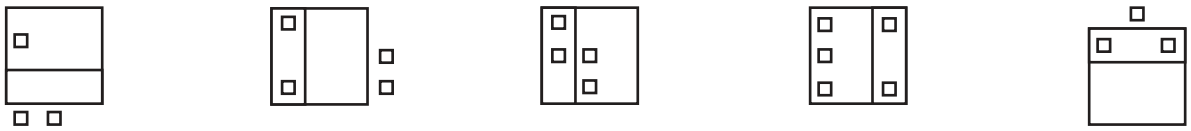

A B C D E

© 11pluscentre.co.uk
All Rights Reserved

ODD ONE OUT

6

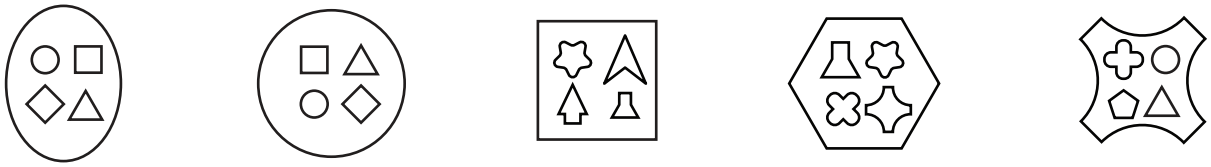

A B C D E

7

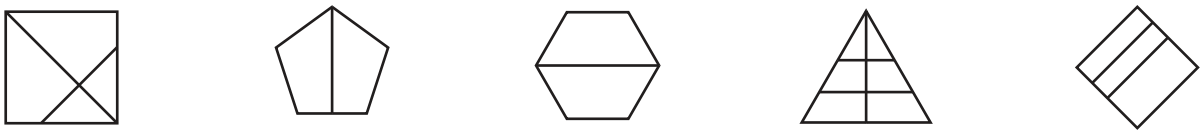

A B C D E

8

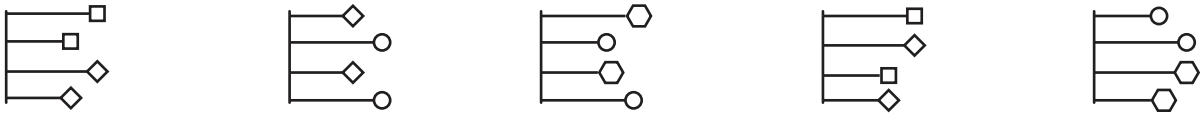

A B C D E

9

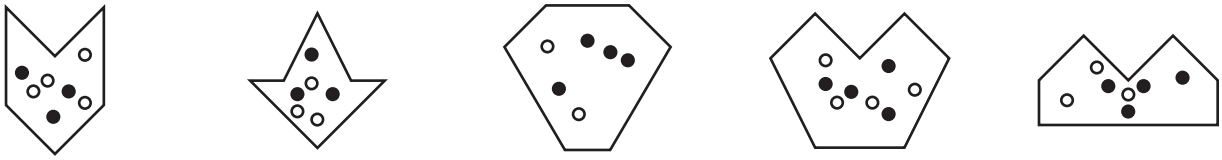

A B C D E

10

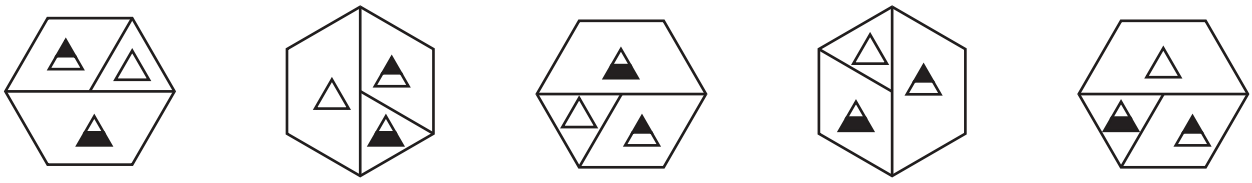

A B C D E

© 11pluscentre.co.uk
All Rights Reserved

Proceed to the next page
> > >

ODD ONE OUT

11

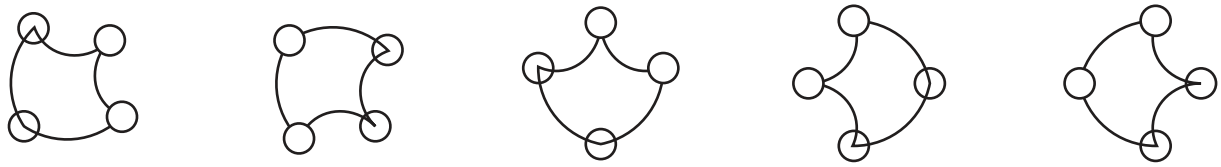

A B C D E

12

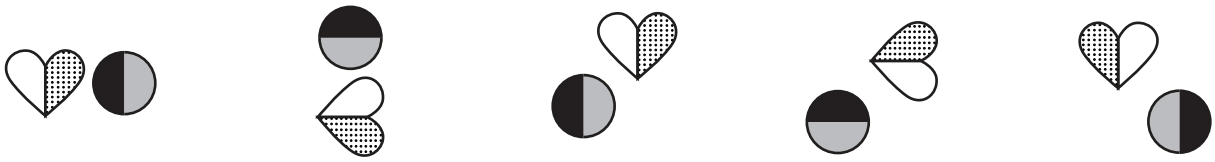

A B C D E

13

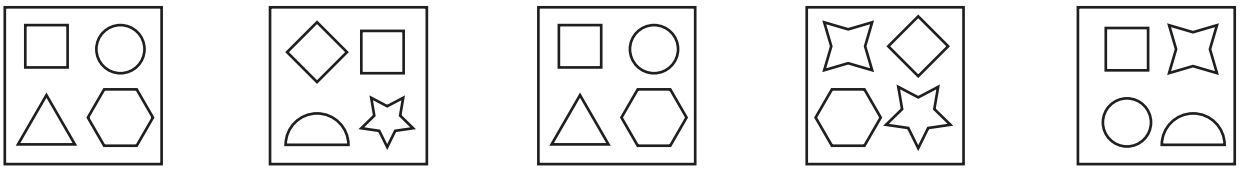

A B C D E

14

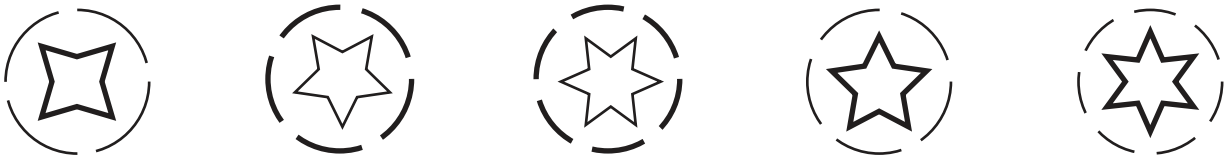

A B C D E

15

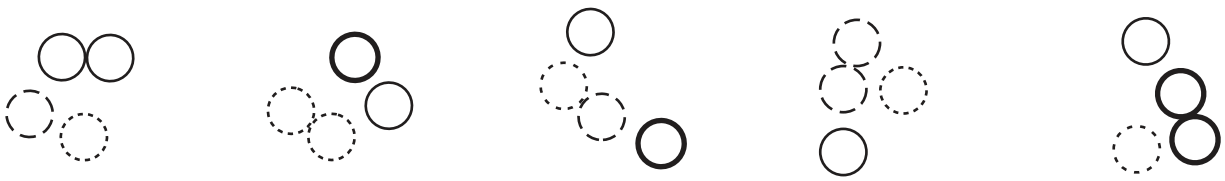

A B C D E

© 11pluscentre.co.uk
All Rights Reserved

Proceed to the next page
> > >

ODD ONE OUT

16

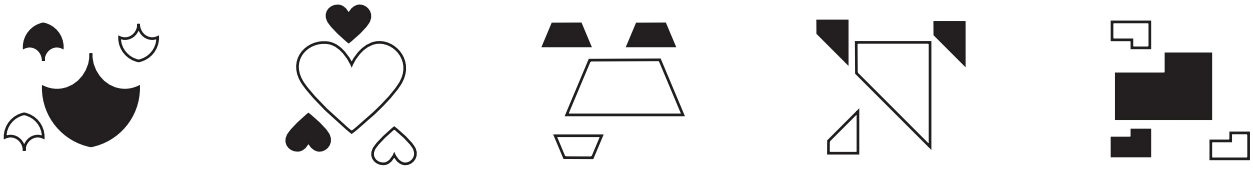

A B C D E

17

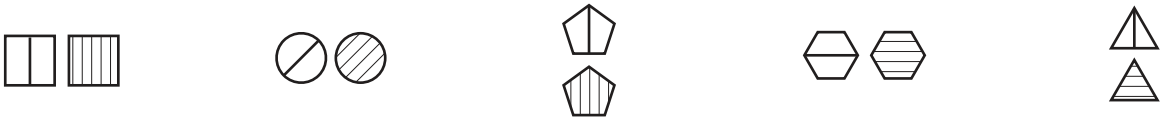

A B C D E

18

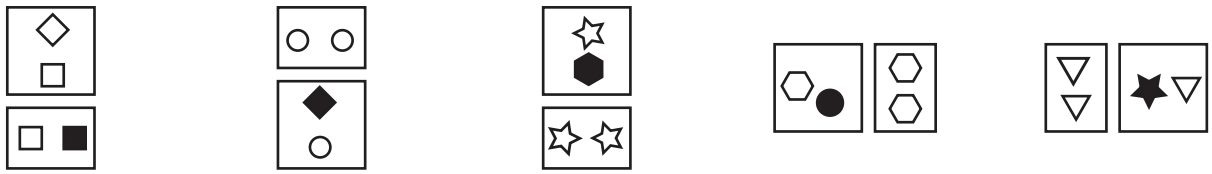

A B C D E

19

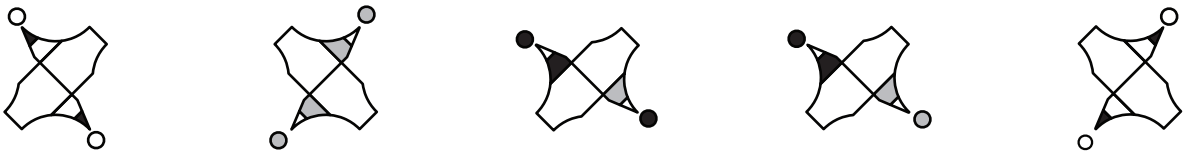

A B C D E

20

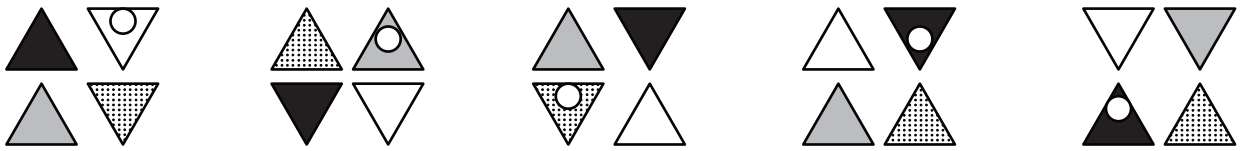

A B C D E

© 11pluscentre.co.uk
All Rights Reserved

The End

NON-VERBAL REASONING

ODD ONE OUT

Paper 3 : Challenging Level

ANSWER SHEET

Pupil's name:	Date of test:
School name:	Date of birth:

Instructions:

Mark your answers like this: A

Example	Q1	Q2	Q3	Q4	Q5	Q6	Q7	Q8	Q9	Q10
A	A	A	A	A	A	A	A	A	A	A
B	B	B	B	B	B	B	B	B	B	B
C	C	C	C	C	C	C	C	C	C	C
D	D	D	D	D	D	D	D	D	D	D
E	E	E	E	E	E	E	E	E	E	E

Q11	Q12	Q13	Q14	Q15	Q16	Q17	Q18	Q19	Q20
A	A	A	A	A	A	A	A	A	A
B	B	B	B	B	B	B	B	B	B
C	C	C	C	C	C	C	C	C	C
D	D	D	D	D	D	D	D	D	D
E	E	E	E	E	E	E	E	E	E

THE END

All Rights Reserved © 11pluscentre.co.uk