Magdalen College School
7+ Maths Sample Questions

1. Match each addition to a multiplication.

One is done for you.

5 + 5 + 5	8 x 8
8 + 8 + 8 + 8 + 8 + 8 + 8 + 8	7 x 3
7 + 7 + 7	5 x 3
5 + 5 + 5 + 5 + 5	5 x 5

---

2. Write these numbers in the circles.

All the numbers must be in order.

280 79 340

10 ◯ 270 ◯ 285 ◯ 480

smallest **largest**

---

3. | 4 | 7 | 8 | 9 |

Use each card once to make the largest total:

		+		

What is the total?

4.

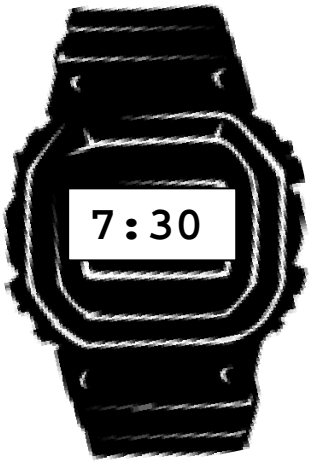

Mark's watch shows this time:

Tom's watch shows the same time.

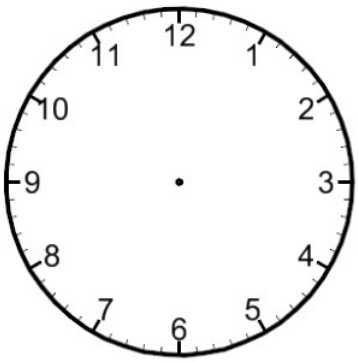

Draw the hands on his watch:

5. Write the answer:

$72 - 45 =$

6.

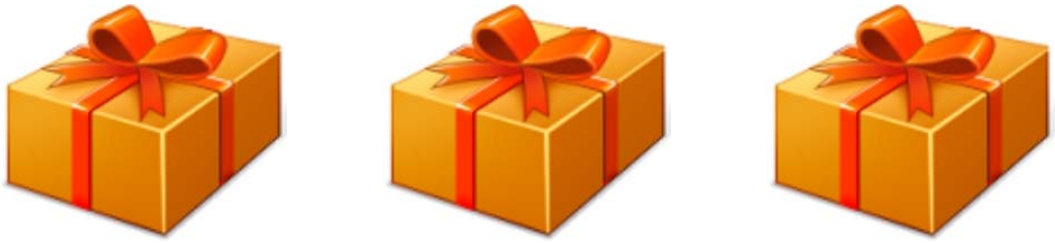

Tom has **2m 40 cm** of ribbon.

He cuts it into **3** equal pieces.

How long is each piece? m cm

---

7. Write the missing number to make this correct.

$\frac{1}{4}$ of **16** = $\frac{1}{2}$ of ☐