Key stage 1

Level 2

Mathematics booklet

2003

Name

Score

Level and grade

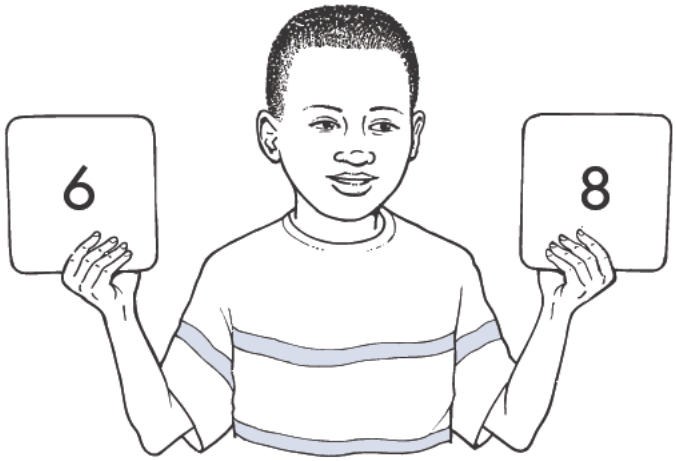

Sourced from www.11pluscentre.co.uk

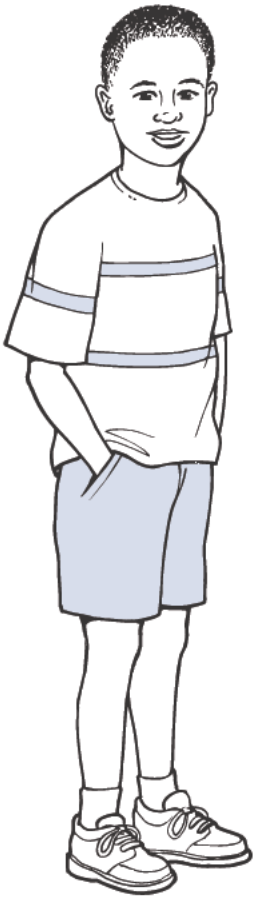

Desi

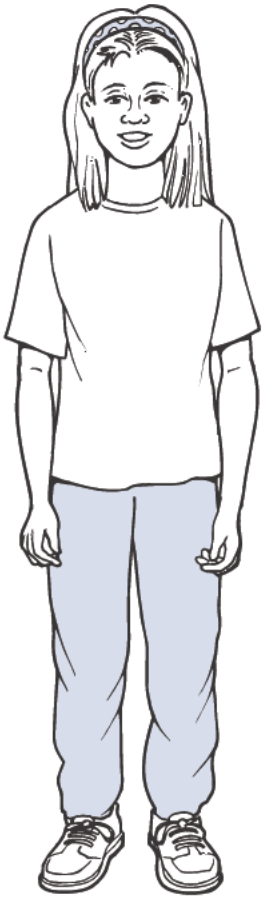

Ella

Sourced from www.11pluscentre.co.uk

Practice question

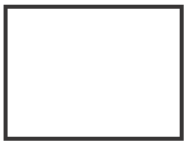

a

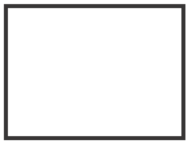

b

Sourced from www.11pluscentre.co.uk

2

c

3

kilograms

metres

hours

centimetres

litres

d

Ella is **97** tall.

Sourced from www.11pluscentre.co.uk

4

months

e

5

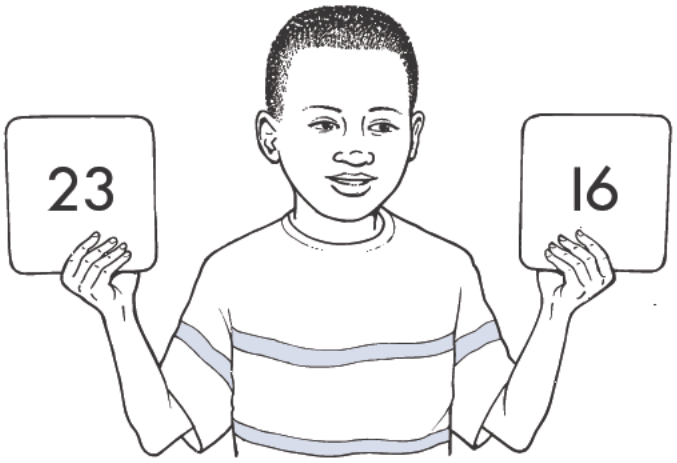

f

Sourced from www.11pluscentre.co.uk

Practice question

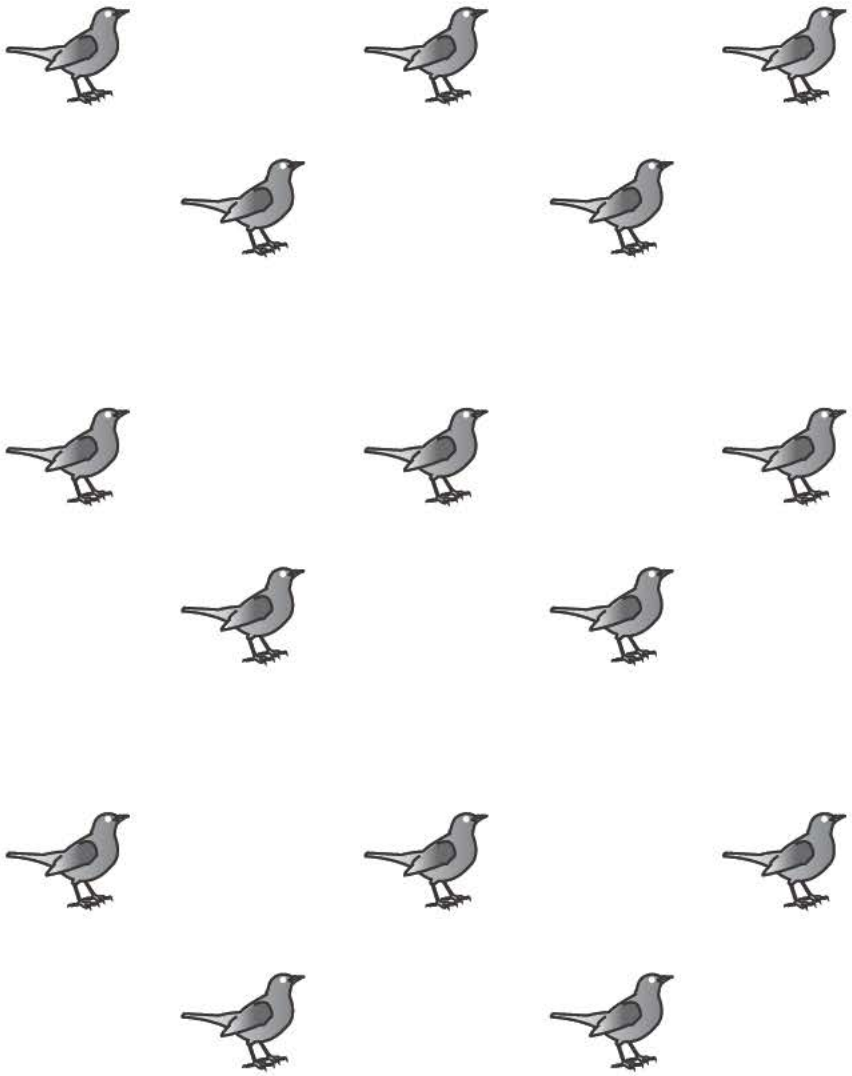

How many birds are there?

birds

Sourced from www.11pluscentre.co.uk

6 One marble fits in each space in the box.

Tick (✓) the box which can hold **18** marbles.

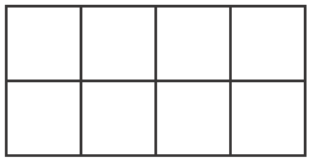

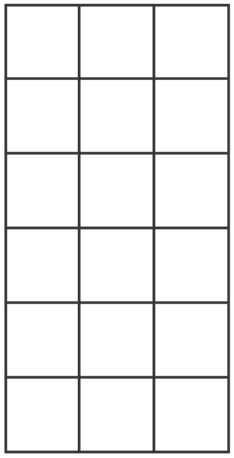

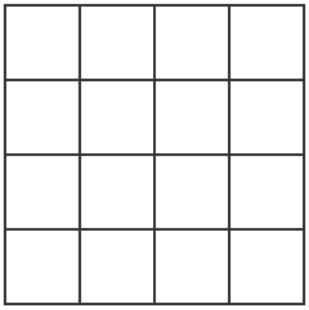

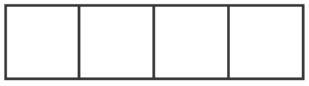

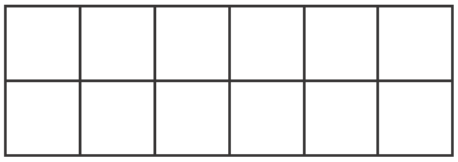

Sourced from www.11pluscentre.co.uk

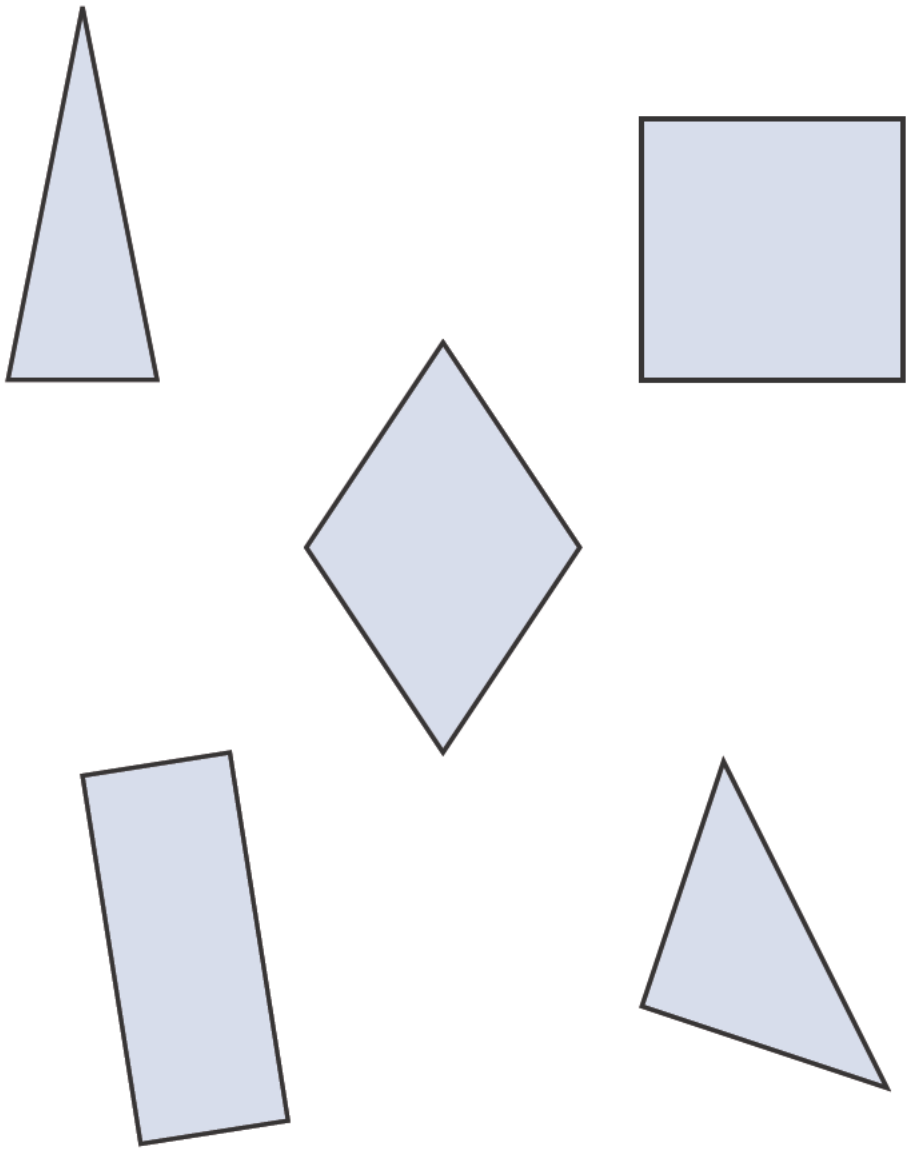

7 One shape has **2 long** sides and **2 short** sides.

Tick (✓) it.

Sourced from www.11pluscentre.co.uk

8 Write four **different** numbers to make these correct.

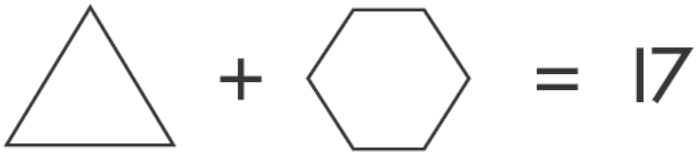

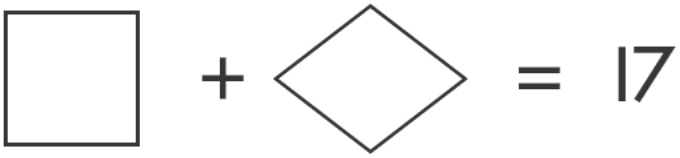

9 Ella wants to buy one banana.

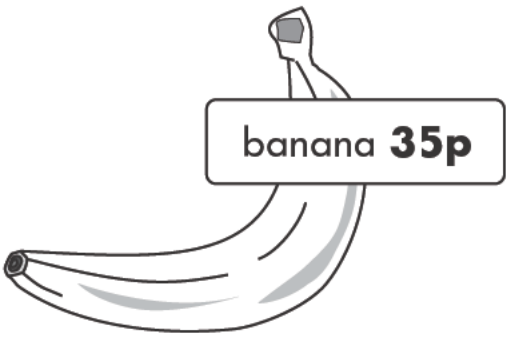

She has **20p**

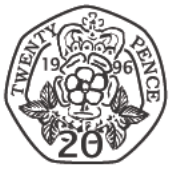

How much **more** money does she need? _____ p

Sourced from www.11pluscentre.co.uk

10 Write the missing number.

$$\square + 8 = 68$$

11 **Weather chart**

	morning	afternoon
Monday	☀	☁
Tuesday	☁	☁
Wednesday	☀	☁
Thursday	☀	☀
Friday	☀	☁

How many **mornings** were sunny ☀ ? _____ mornings

Sourced from www.11pluscentre.co.uk

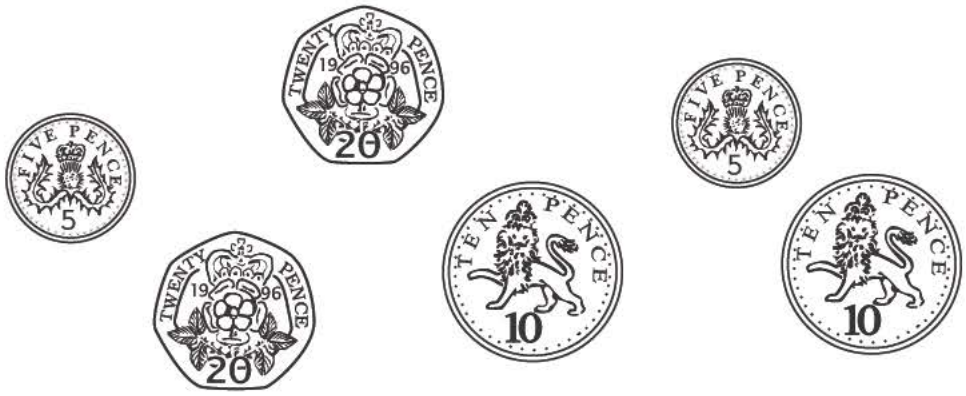

12 Desi and Ella share this money equally.

How much do they each get? _____ p

13 Here are some numbers.

43 89 64 ~~28~~ 51

Write the numbers in order.

One is done for you.

smallest **largest**

28 ☐ ☐ ☐ ☐

Sourced from www.11pluscentre.co.uk

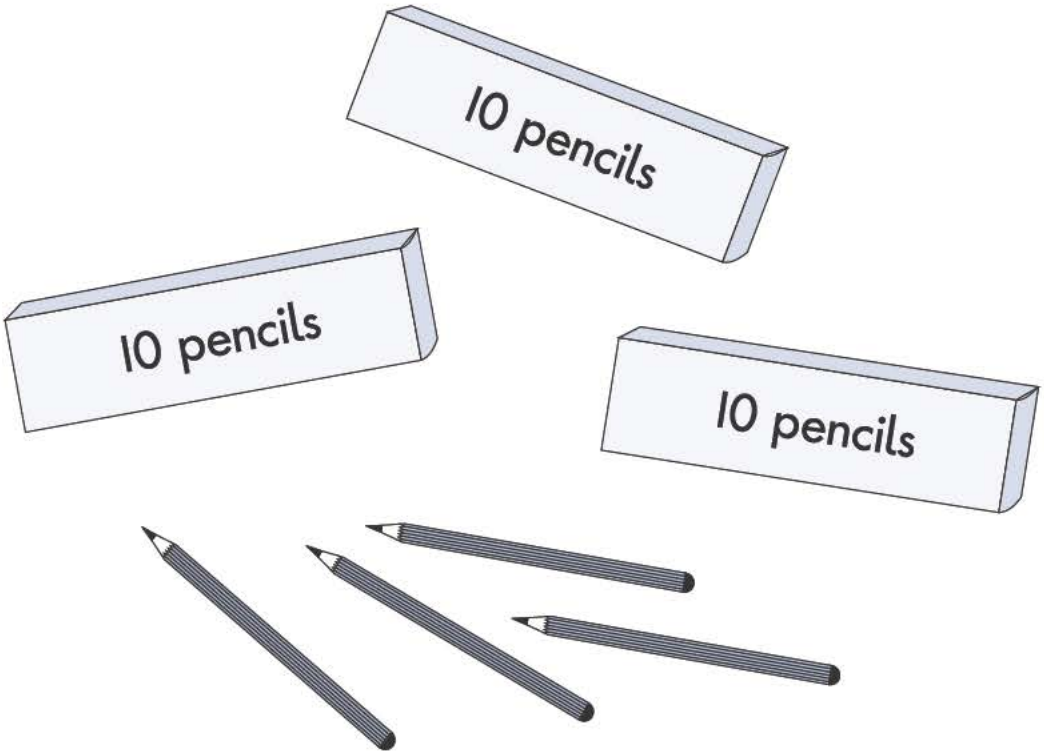

14 There are **10** pencils in each box and **4** more pencils.

How many pencils are there **altogether**? pencils

Sourced from www.11pluscentre.co.uk

15 Write the answer.

$$30 - 15 =$$

16 Write the **two** missing numbers in this sequence.

5
9
11
13
17
19

Sourced from www.11pluscentre.co.uk

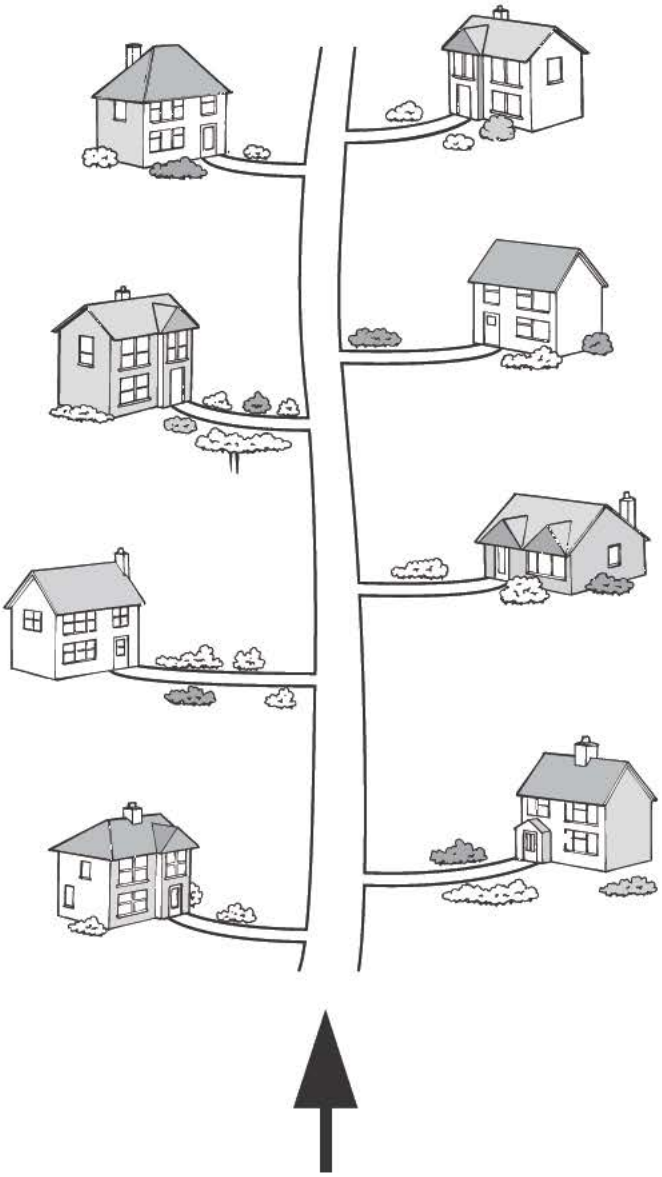

17 Look at this map.

Desi starts here

Desi's house is the **2nd** on the **left**.

Tick (✓) it.

Sourced from www.11pluscentre.co.uk

18 Write numbers in the boxes to make this correct.

18	+		−		=	18

19 Write the missing number.

One is done for you.

5	→	**double** and **add 3**	→	13

8	→	**double** and **add 3**	→	

Sourced from www.11pluscentre.co.uk

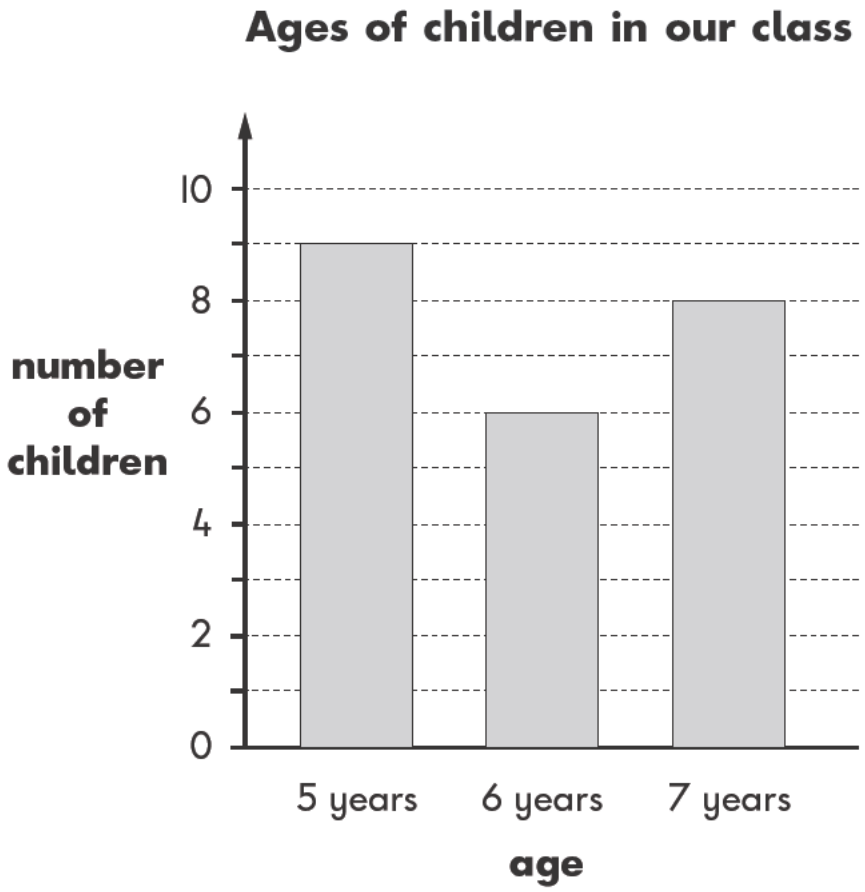

20 Class 2 made a graph.

a How many children are **5** years old? children

b What is the **total** number of children in the class?

children

Sourced from www.11pluscentre.co.uk

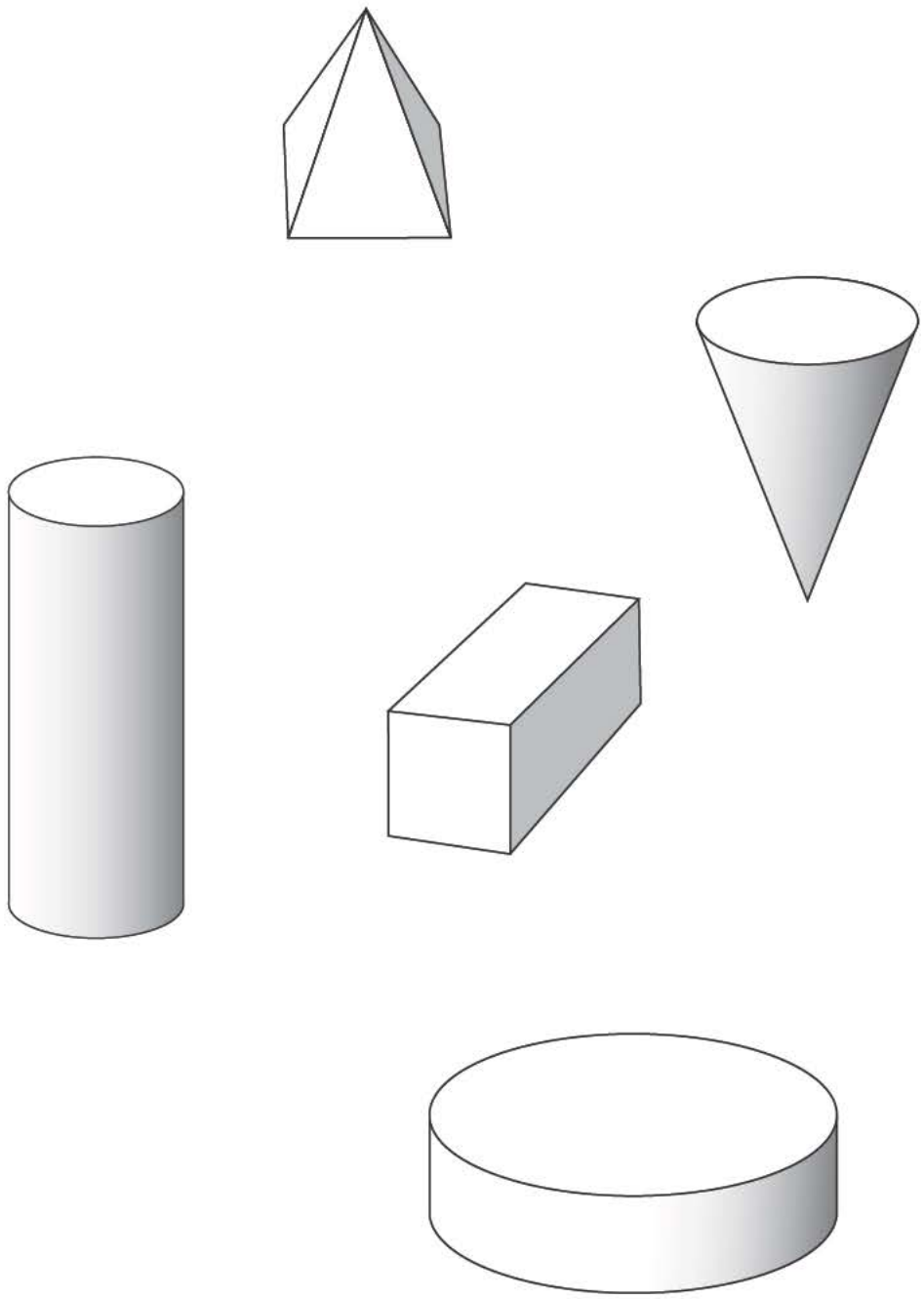

21 Tick (✓) **each** picture of a **cylinder**.

Sourced from www.11pluscentre.co.uk

22 Write the missing digits to make this correct.

	0	+	2		=	3	3		

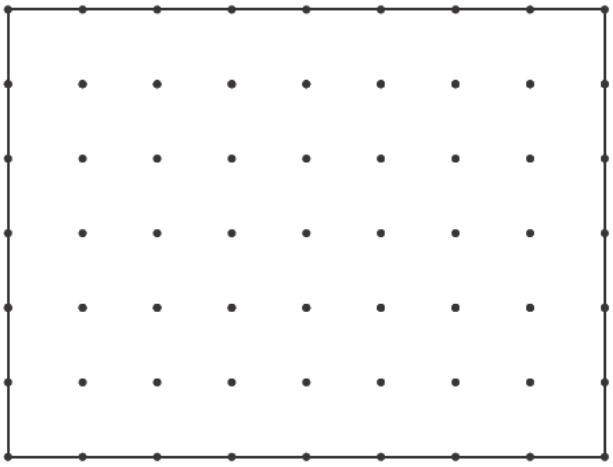

23 Divide this shape into **4** equal parts.

Use a ruler.

Sourced from www.11pluscentre.co.uk

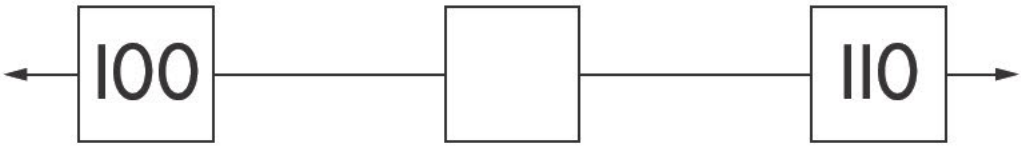

24 Write the number which is **halfway** between these numbers.

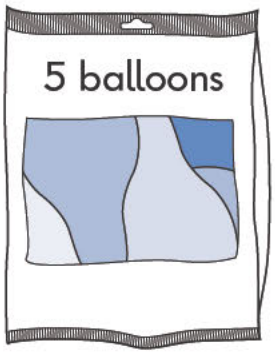

25 Desi needs **18** balloons.

The shop sells balloons in packs of **5**.

How many packs does he need to buy? packs

Sourced from www.11pluscentre.co.uk

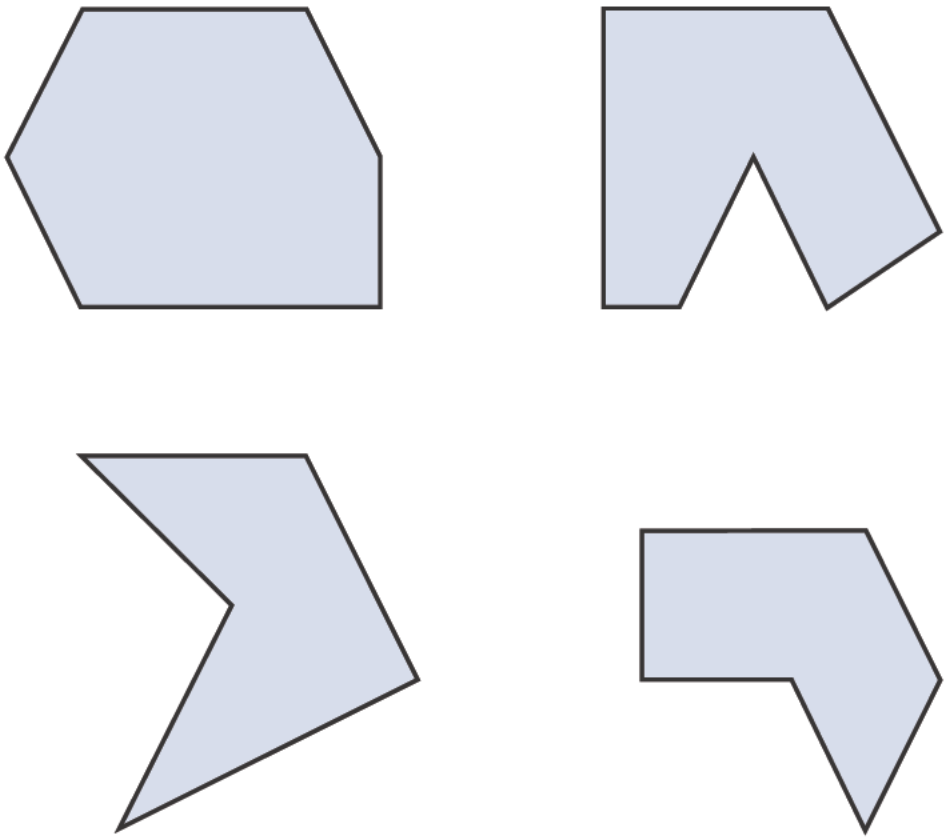

26 Two of these shapes are **not** hexagons.

Draw a cross (×) on each shape which is **not** a hexagon.

Sourced from www.11pluscentre.co.uk

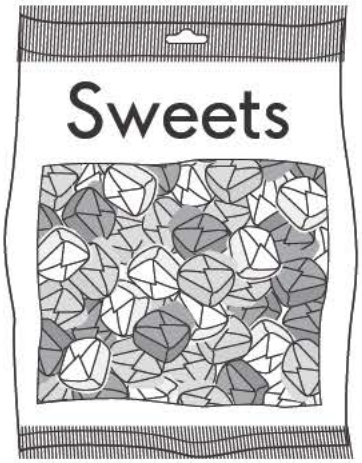

27 There are **60** sweets in a bag.

20 sweets are red.

16 sweets are yellow.

The rest are green.

How many sweets are green?

Show how you work it out in the box.

green sweets

Sourced from www.11pluscentre.co.uk

Sourced from www.11pluscentre.co.uk

Sourced from www.11pluscentre.co.uk

© Qualifications and Curriculum Authority 2003

255731

Sourced from www.11pluscentre.co.uk