Key stage 1

Level 3

Mathematics booklet

2003

Name

Score

Level

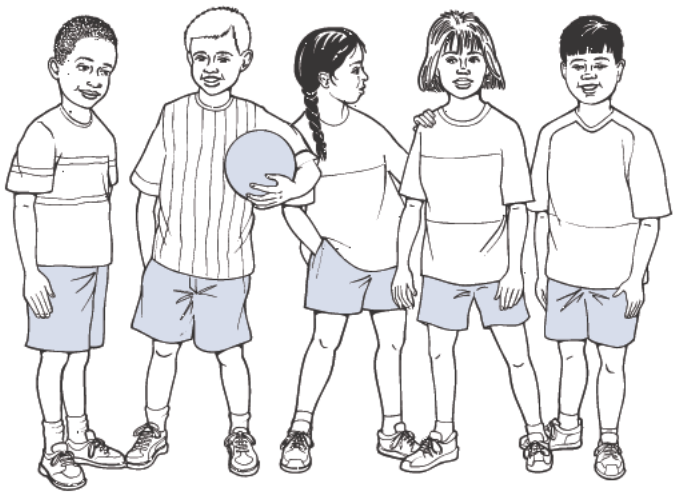

Sourced from www.11pluscentre.co.uk

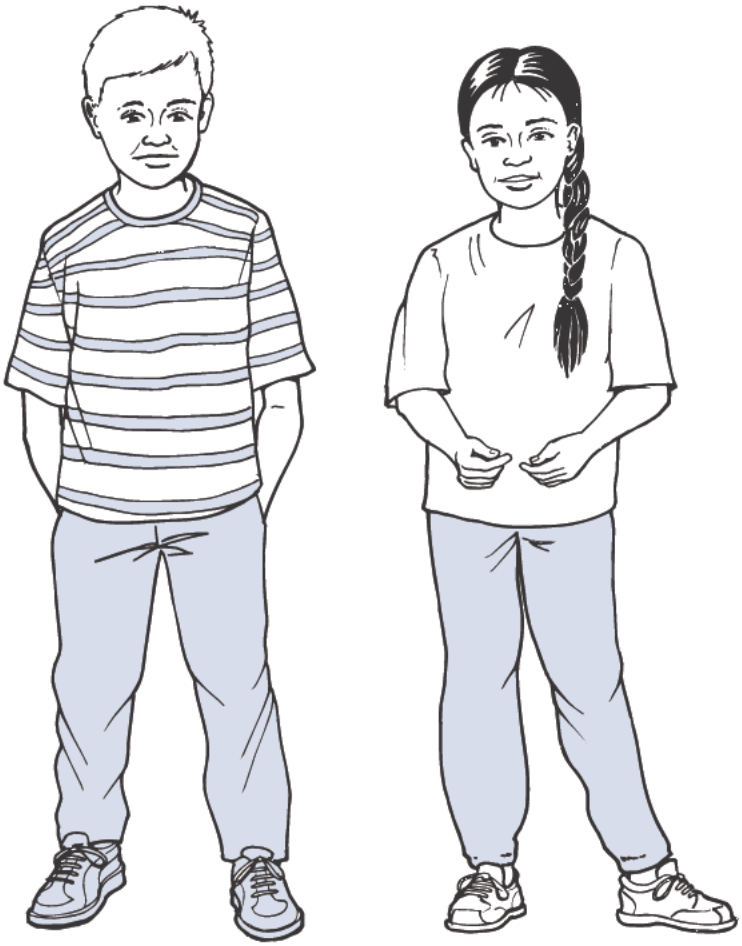

Harry Sita

Sourced from www.11pluscentre.co.uk

Practice question

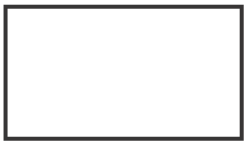

a

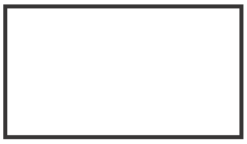

b

Sourced from www.11pluscentre.co.uk

2

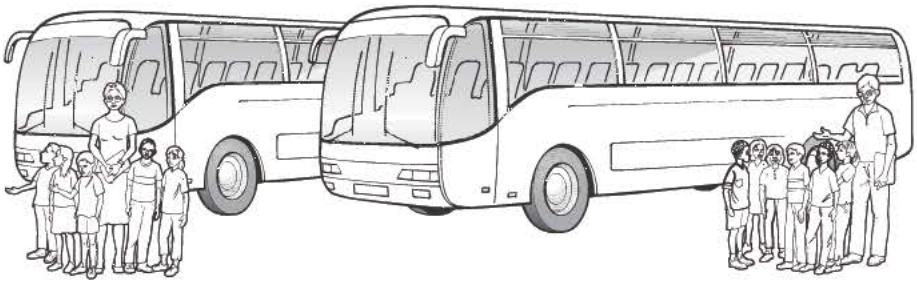

c

3

faces

d

Sourced from www.11pluscentre.co.uk

4

e

5

grams

f

Sourced from www.11pluscentre.co.uk

Practice question

Here are some signs.

$=$ $+$ $-$

Write a sign in each box to make this correct.

90 ☐ 70 ☐ 20

6 Here are some signs.

$\times$ $=$ $\div$

Write a sign in each box to make this correct.

20 ☐ 4 ☐ 5

Sourced from www.11pluscentre.co.uk

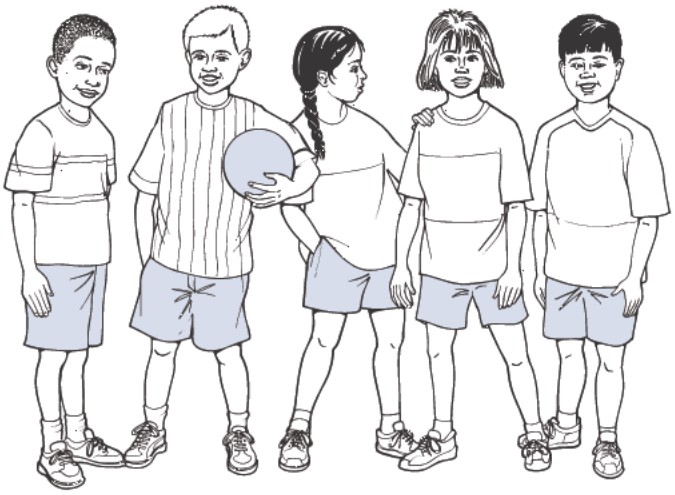

7 There are **35** children.

They get into teams of **5**

How many teams are there altogether? teams

8 Write the missing number.

256 to the nearest **100** →

Sourced from www.11pluscentre.co.uk

9 Write the total.

138 + 62 =

10 Look at these amounts.

£70.07 £70.70

£7.70 £7.07

Write the amounts in order in the boxes.

£	£	£	£

least **most**

Sourced from www.11pluscentre.co.uk

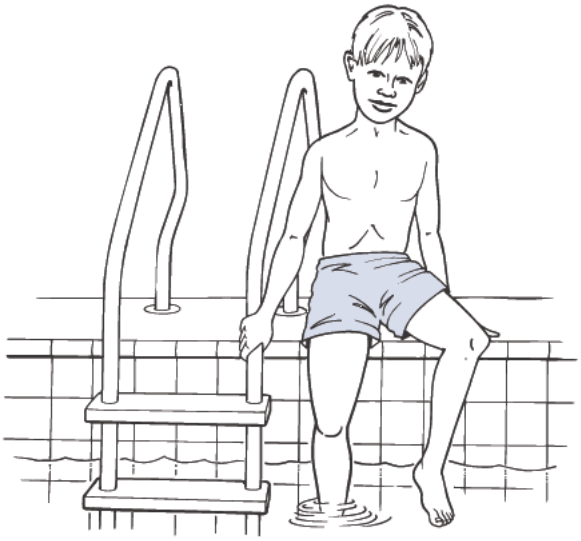

11 The table shows the times when some children start their swimming lessons.

name	time
Desi	9. 15 am
Ella	9.45 am
Harry	8.45 am
Sita	7. 15 am
Tom	8. 15 am
Vicky	7.45 am

Which **2** children have lessons between Harry and Sita?

[ ] **and** [ ]

Sourced from www.11pluscentre.co.uk

12 Look at these digit cards.

8	9	7

a Use each card **once** to make the **largest** number.

b Use each card **once** to make the smallest **even** number.

Sourced from www.11pluscentre.co.uk

13 **One** shape is in the wrong place on this sorting diagram.

Draw a cross (×) on it.

	is a triangle	is **not** a triangle
has a right angle	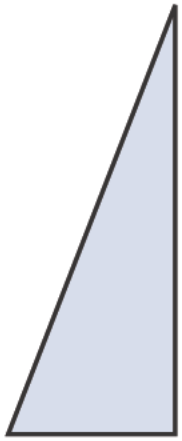	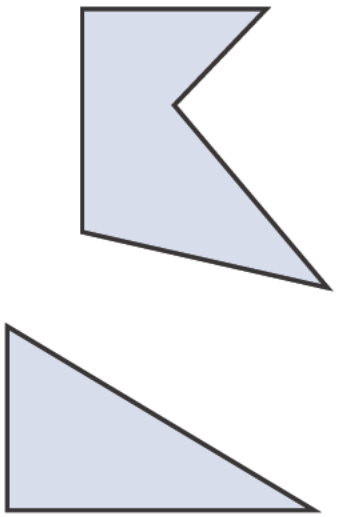
does **not** have a right angle	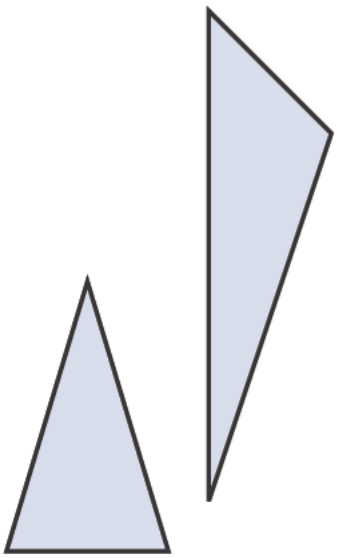	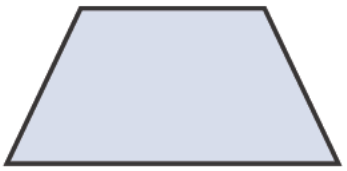

Sourced from www.11pluscentre.co.uk

14 Harry leaves school at 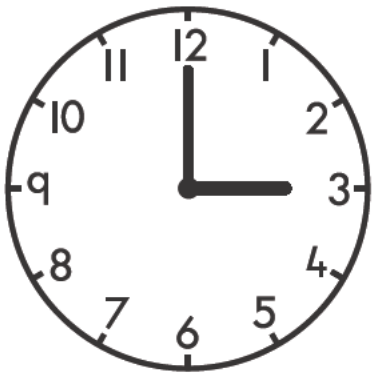

He gets home at 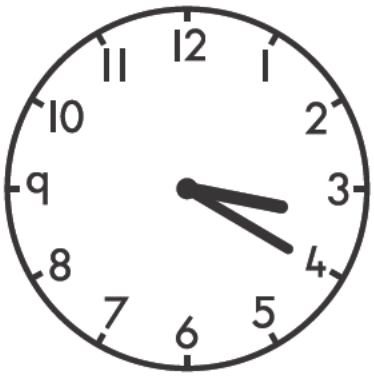

How long does he take to get home? minutes

Sourced from www.11pluscentre.co.uk

15 Match each addition to its answer.

One is done for you.

20 + 20 + 20	60
80 + 80 + 80 + 80	300
60 + 60 + 60 + 60 + 60	340

320

30

360

Sourced from www.11pluscentre.co.uk

16 Write the answer.

$$176 - 49 =$$

17

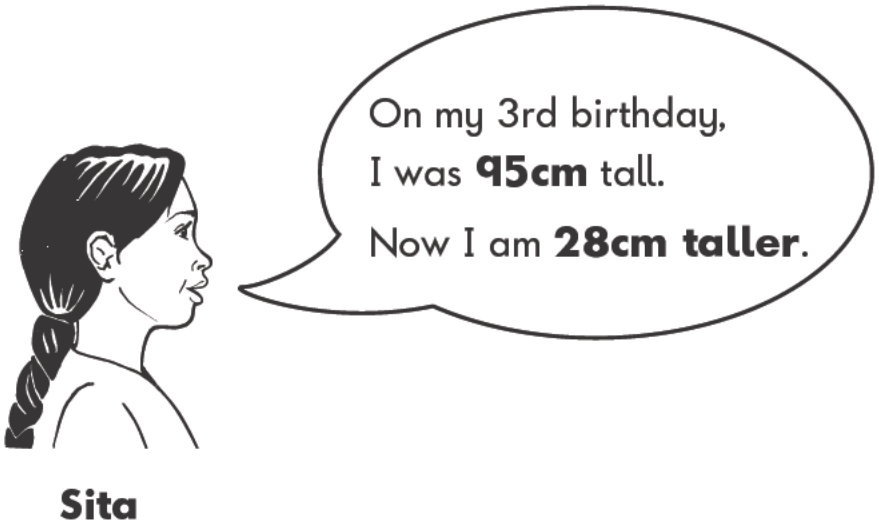

How tall is Sita now? _____ cm

Sourced from www.11pluscentre.co.uk

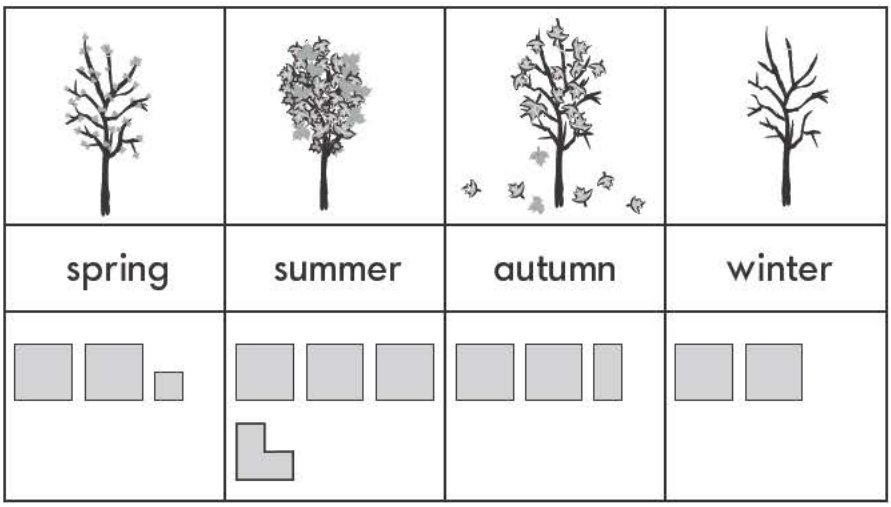

18 Some children made a pictogram.

Seasons our birthdays are in

stands for → 4 children

a There is an **even** number of birthdays in **2** seasons.

Which seasons are they?

_____ **and** _____

b How many children have a birthday in the **summer**?

_____ children

Sourced from www.11pluscentre.co.uk

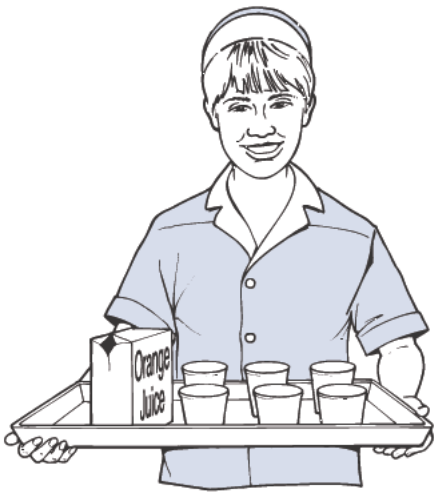

19 A carton of orange fills **6** cups.

Mrs Green wants to fill **50** cups with orange.

How many cartons of orange does she need to buy?

Show how you work it out in the box.

cartons

Sourced from www.11pluscentre.co.uk

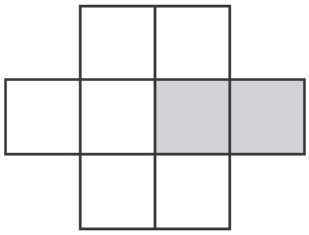

20 Some squares have been shaded.

Shade more squares so that $\frac{3}{4}$ of the shape is shaded.

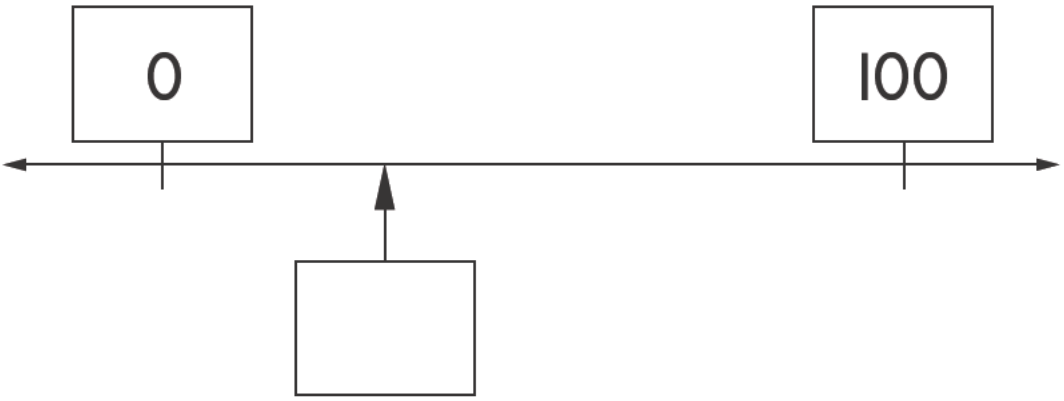

21 Estimate the number marked by the arrow.

Write the number in the empty box.

Sourced from www.11pluscentre.co.uk

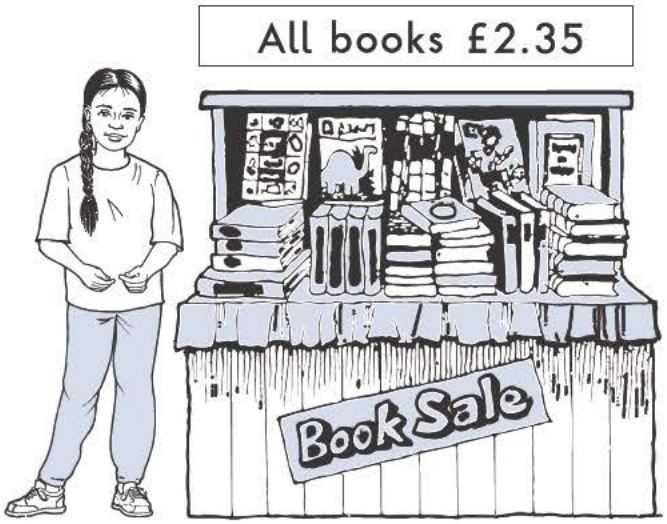

22 Sita had **£10**

She spent **£2.35**

How much money did she have left?

£

Sourced from www.11pluscentre.co.uk

23 Sita had a square.

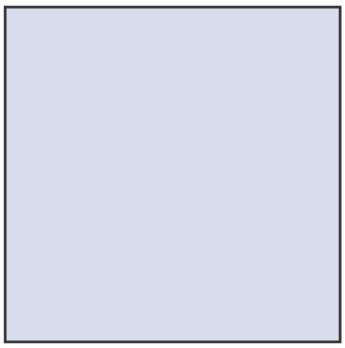

She cut a triangle of this size off **each** corner.

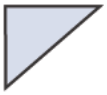

What is the name of the shape that is left?

Tick (✓) it.

square

pentagon

hexagon

heptagon

octagon

Sourced from www.11pluscentre.co.uk

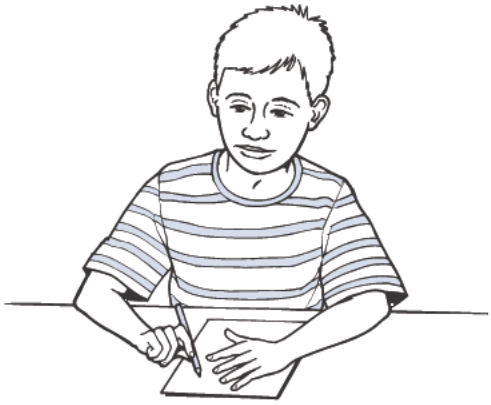

24 Harry worked out the correct answer to **70 ÷ 5**

His answer was **14**

Show how he could have worked out his answer.

14

Sourced from www.11pluscentre.co.uk

25 Write the missing number in the box.

$$456 + \square = 710$$

26 Write a number in each box to make this correct.

$$300 \div 2 = \square \times \square$$

Sourced from www.11pluscentre.co.uk

Sourced from www.11pluscentre.co.uk

Sourced from www.11pluscentre.co.uk

© Qualifications and Curriculum Authority 2003

255733

Sourced from www.11pluscentre.co.uk