Key stage 1

Mathematics booklet

2004

Name

Score

Level

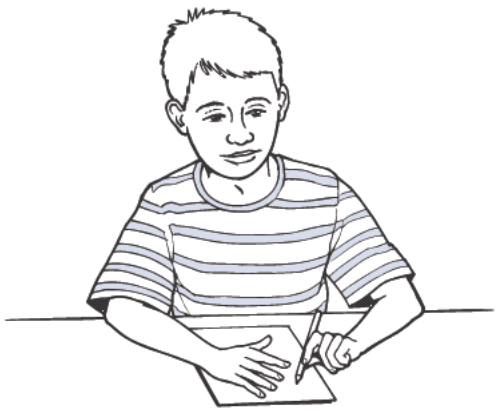

Level 3

Sourced from www.11pluscentre.co.uk

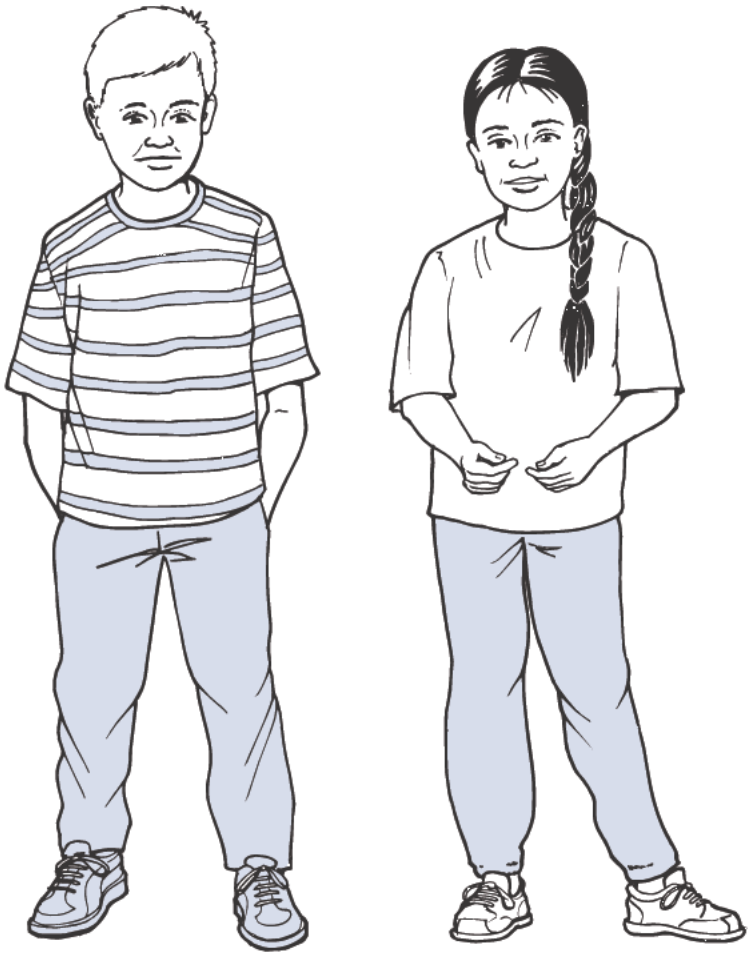

Harry Sita

Sourced from www.11pluscentre.co.uk

Practice question

a

years

b

Sourced from www.11pluscentre.co.uk

2

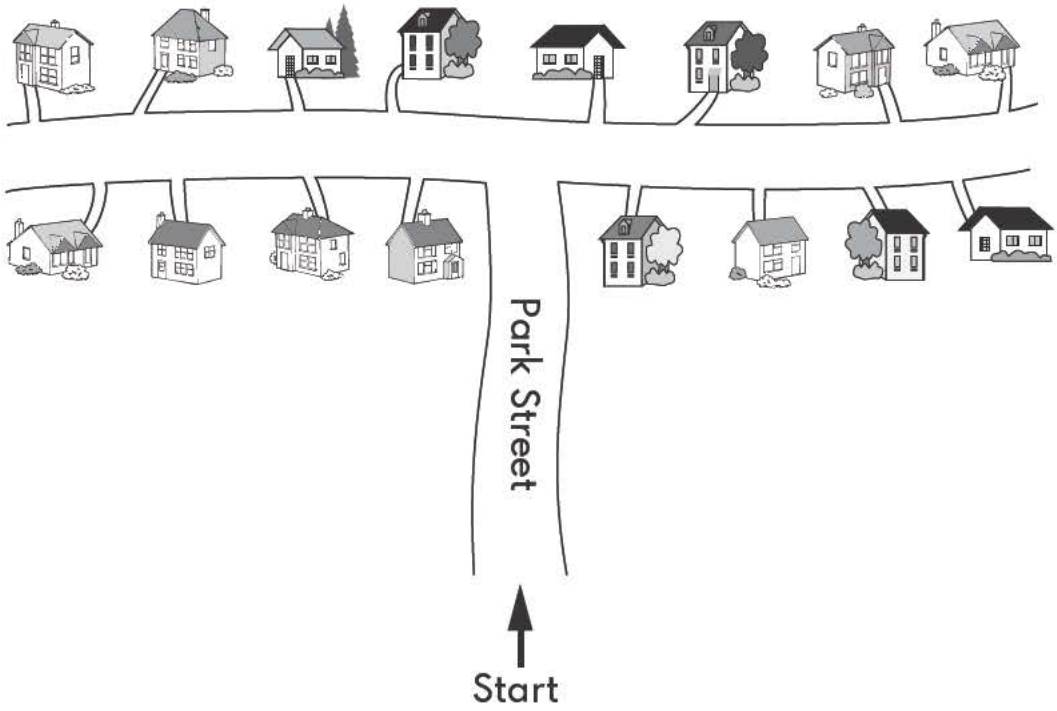

3

children

C

Sourced from www.11pluscentre.co.uk

4

and

d

5

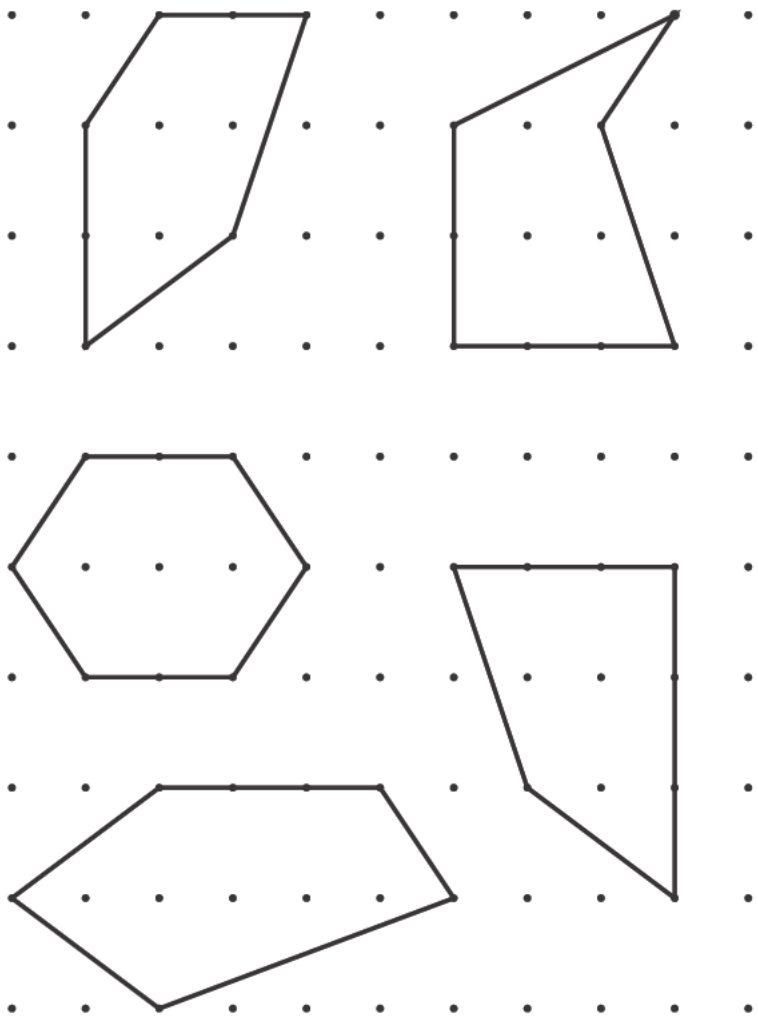

Sourced from www.11pluscentre.co.uk

Practice question

Write the total.

61 + 11 =

6 Write the total.

200 + 40 + 7 =

Sourced from www.11pluscentre.co.uk

7 Match each addition to a multiplication.

One is done for you.

	3×4
$4 + 4 + 4 + 4 + 4$	
	6×5
$3 + 3 + 3$	3×3
$6 + 6 + 6 + 6 + 6$	6×4
$6 + 6 + 6$	4×5
	6×3

Sourced from www.11pluscentre.co.uk

8 Write these numbers in the circles.

All the numbers must be in order.

310 93 281

13 ◯ 280 ◯ 287 ◯ 492

smallest **largest**

9 Write numbers in the boxes to make this correct.

350 + ☐ + ☐ = 420

Sourced from www.11pluscentre.co.uk

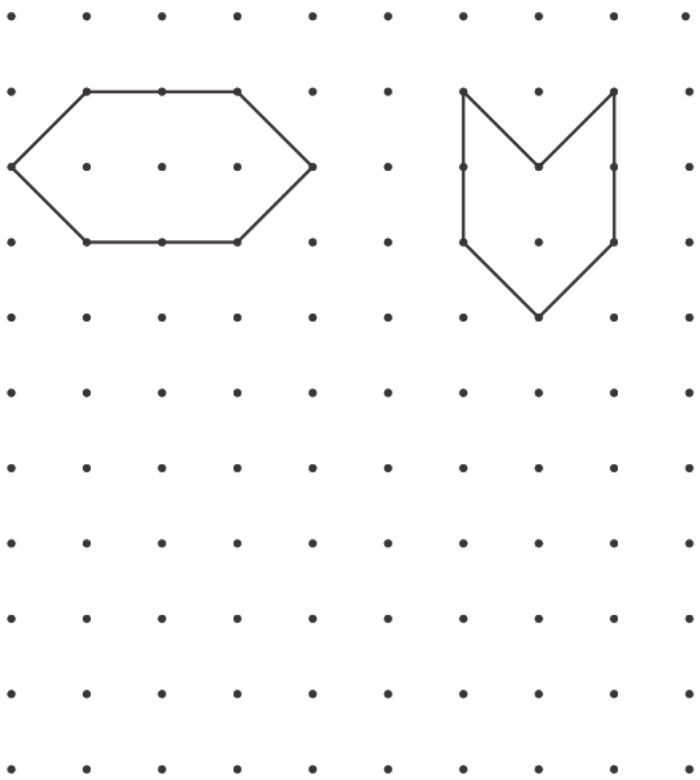

10 Use the dots to draw a **different** hexagon.

You may use a ruler.

11 Write the missing number.

99 4 → **10** more → ☐

Sourced from www.11pluscentre.co.uk

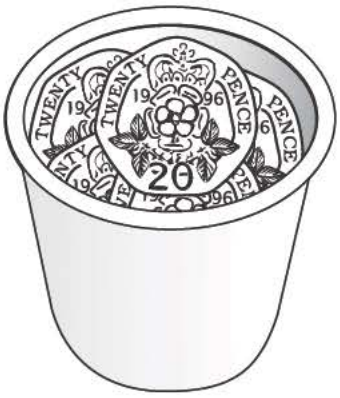

12 Harry saves **20p** coins.

He has saved **£3.20**

How many **coins** has he saved?

Show how you work it out in the box.

coins

Sourced from www.11pluscentre.co.uk

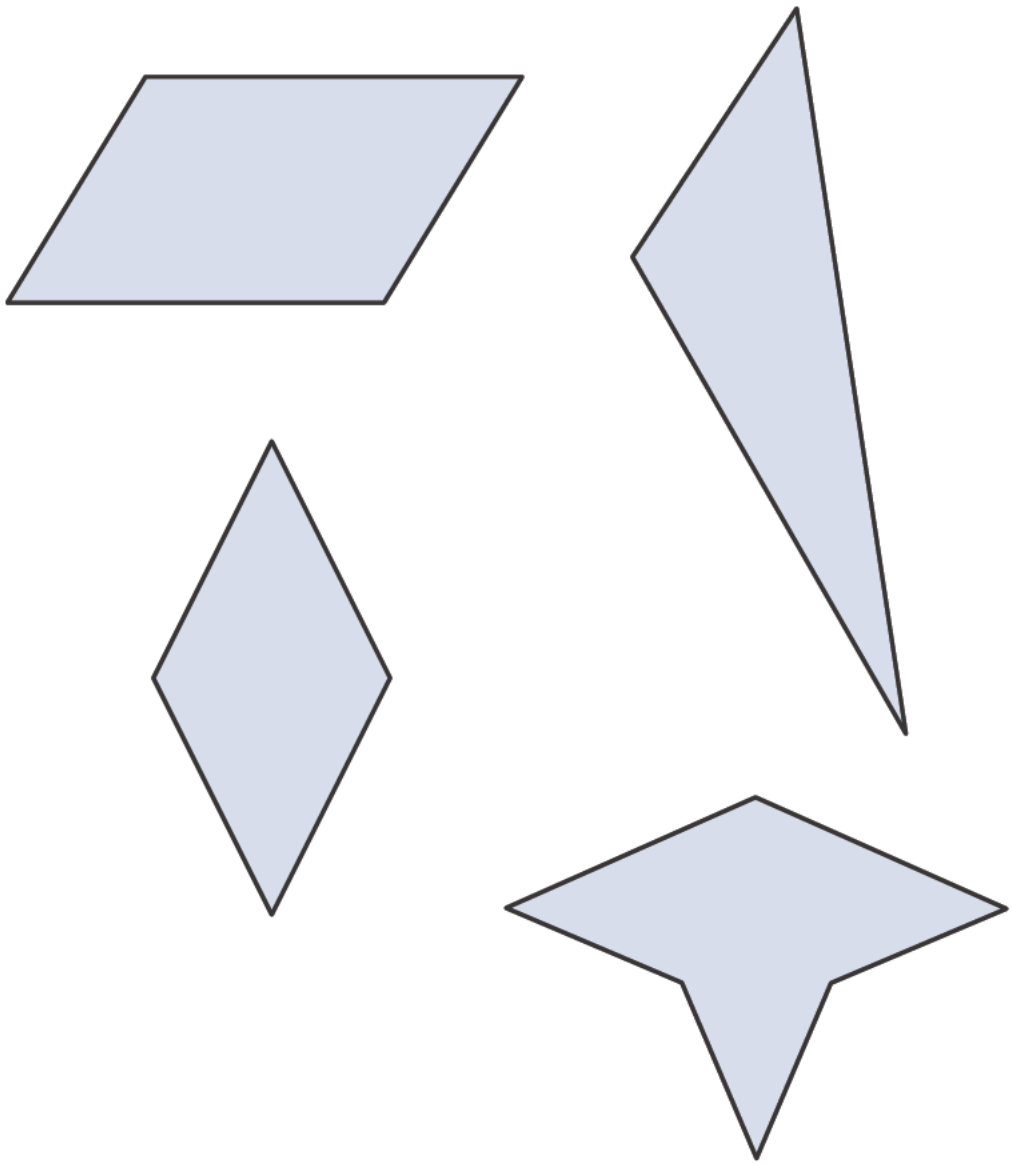

13 **Two** of these shapes have **no** lines of symmetry.

Draw a cross (**×**) on them.

You may use a mirror.

Sourced from www.11pluscentre.co.uk

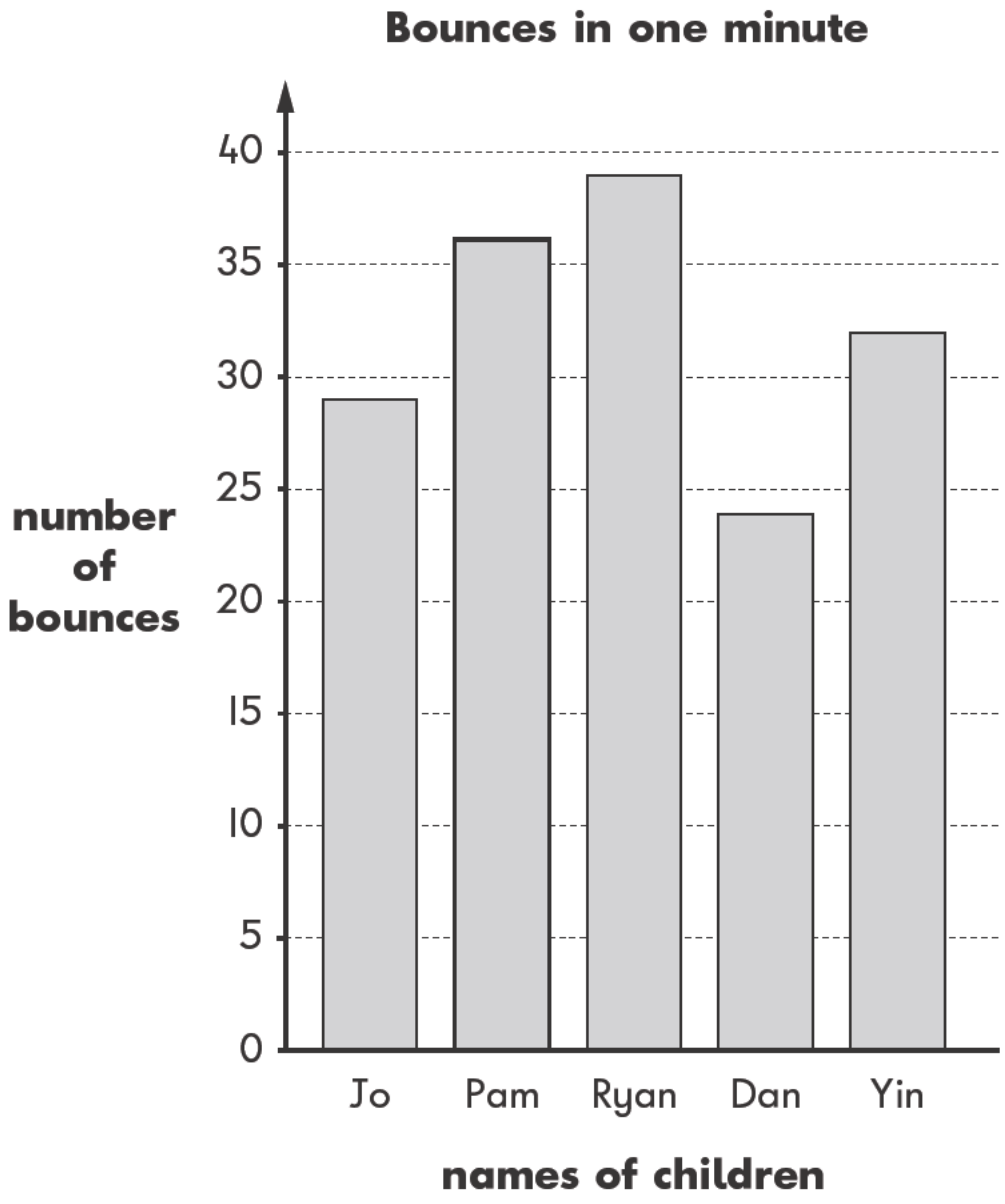

14 Look at this graph.

a Who bounced the ball **between 25 and 35 times?**

and

b How many times did Pam bounce the ball? times

Sourced from www.11pluscentre.co.uk

15 Write the answer.

$$82 - 45 =$$

16 Write the total.

$$156 + 83 =$$

Sourced from www.11pluscentre.co.uk

17

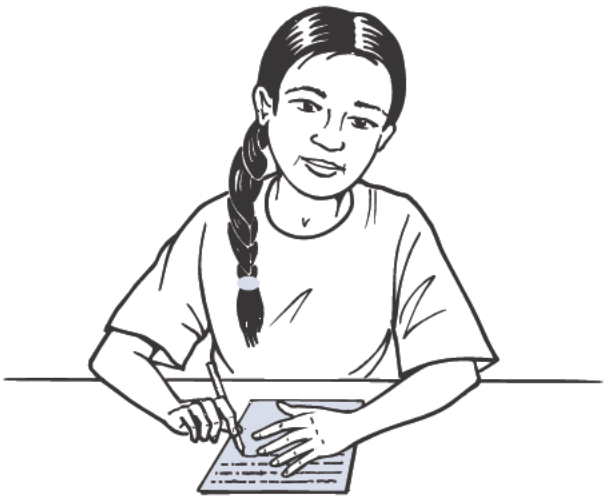

Sita worked out the correct answer to **16 × 5**

Her answer was **80**

Show how she could have worked out her answer.

80

Sourced from www.11pluscentre.co.uk

18

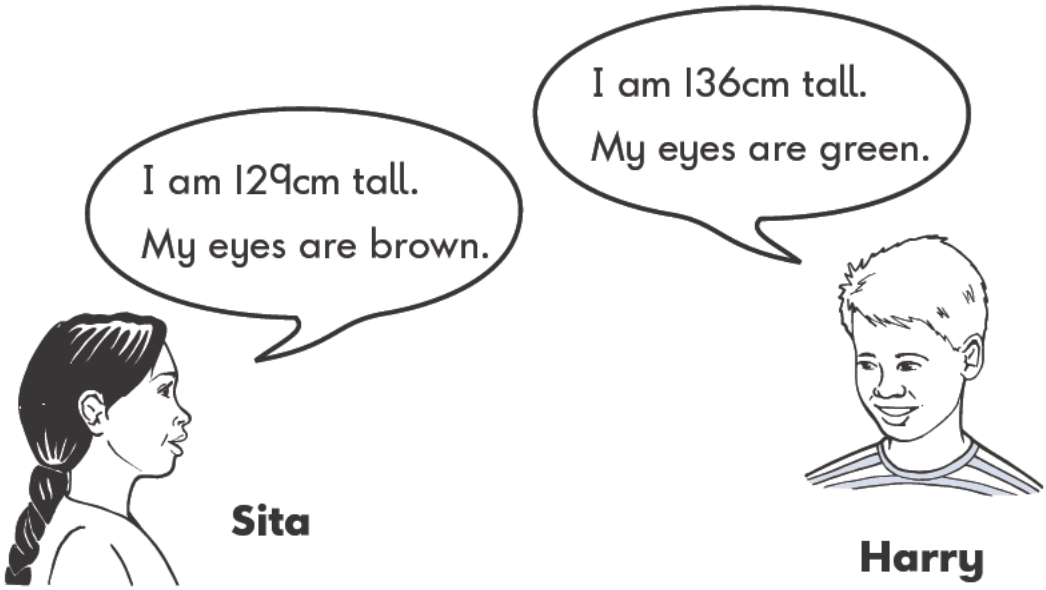

Write Sita's and Harry's names in the correct boxes on the diagram.

	is taller than 130cm	is **not** taller than 130cm
has brown eyes		
does **not** have brown eyes		

Sourced from www.11pluscentre.co.uk

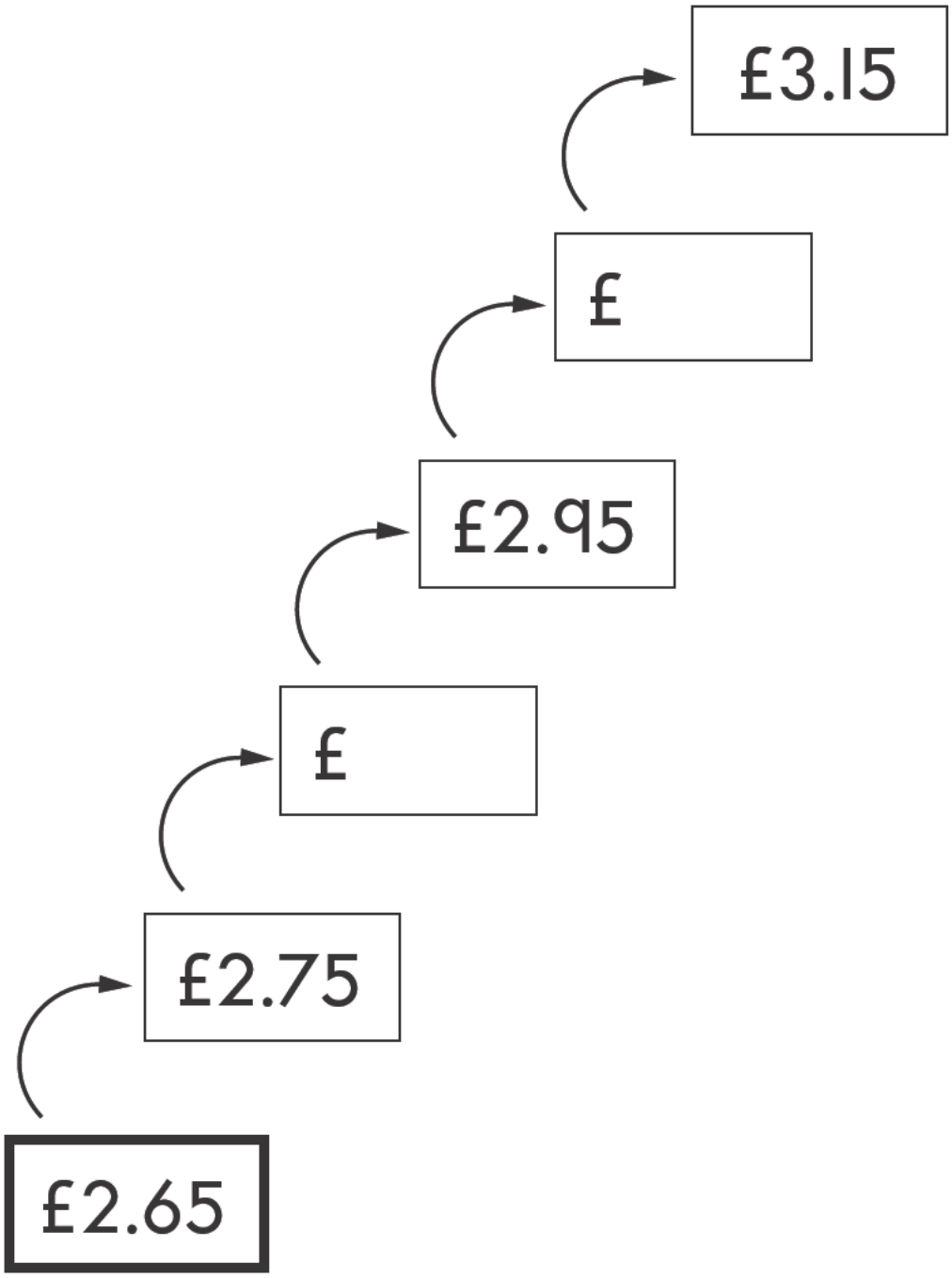

19 Write the missing amounts in this sequence.

The same amount is added each time.

Sourced from www.11pluscentre.co.uk

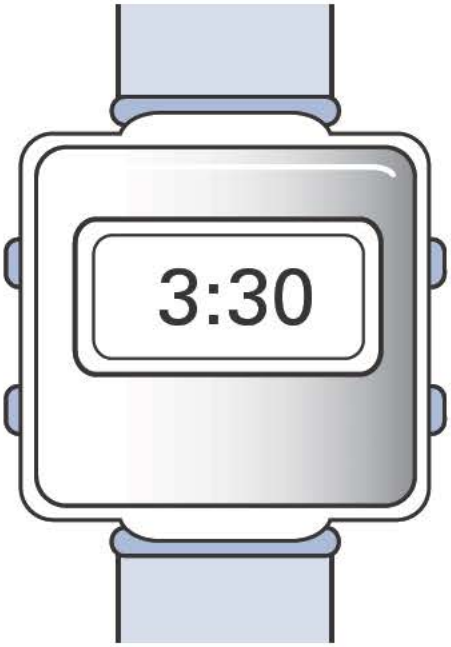

20 Sita's watch shows this time.

Harry's watch shows the same time.

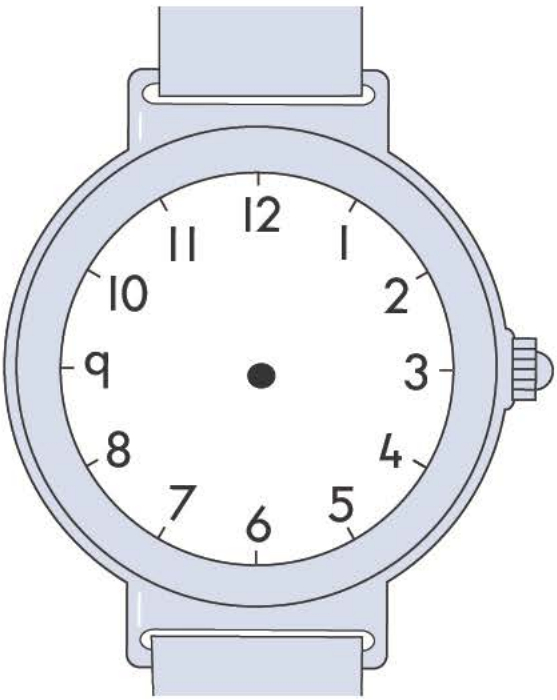

Draw the hands on his watch.

Sourced from www.11pluscentre.co.uk

21 Look at these cards.

3	5	8	6

a Use each card **once** to make the **largest** total.

☐☐ + ☐☐

b What is the total? ☐

Sourced from www.11pluscentre.co.uk

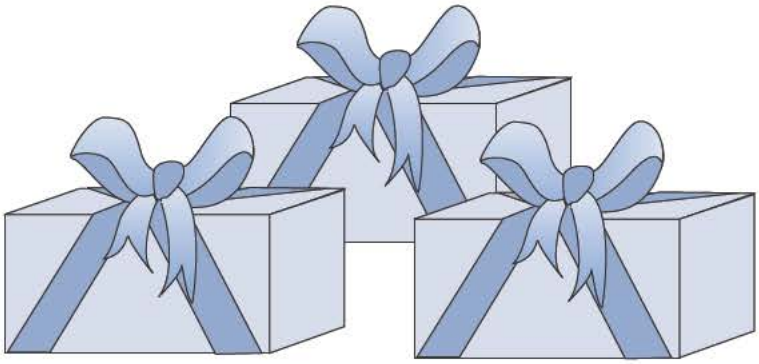

22 Sita has **3m 60cm** of ribbon.

She cuts it into **3** equal pieces.

How long is each piece? m cm

23 Write the missing number to make this correct.

$$\frac{1}{4} \text{ of } 24 = \frac{1}{2} \text{ of } \square$$

Sourced from www.11pluscentre.co.uk

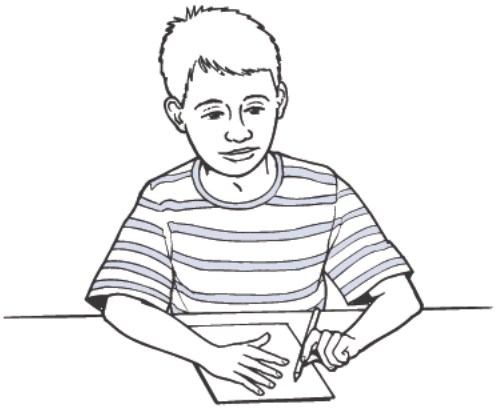

24 Harry does English and maths homework each week.
It takes him a total of two and a half hours.

He spends **80** minutes doing English homework.
How many **minutes** does he spend doing maths homework?

minutes

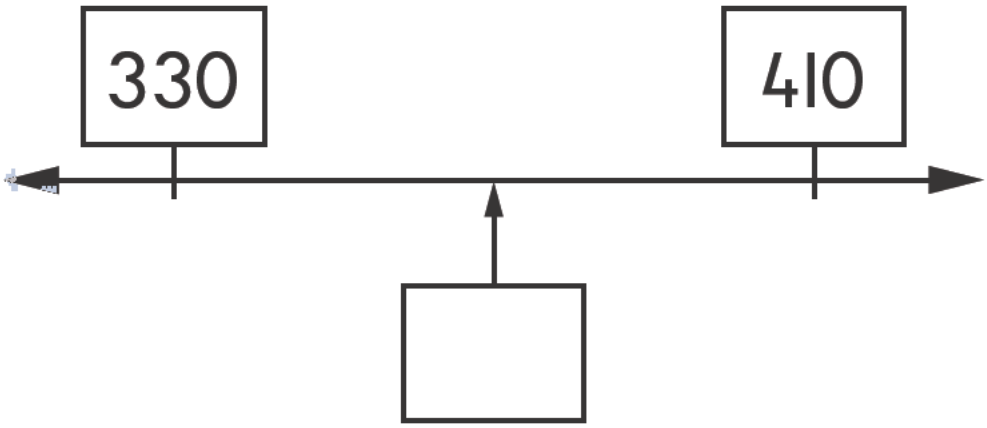

25 Which number comes **halfway** between **330** and **410** ?

Write it in the box.

Sourced from www.11pluscentre.co.uk

26 Write the answer.

$$1000 - 143 =$$

Sourced from www.11pluscentre.co.uk

Sourced from www.11pluscentre.co.uk

Sourced from www.11pluscentre.co.uk

© Qualifications and Curriculum Authority 2004

259901

Sourced from www.11pluscentre.co.uk